Worksheet

05/05/2020

Free on dw-math.com

Problem quickname: 9522

1)

Quick: 9522

Draw a picture of the three-dimensional geometric shape in perspective.

a)

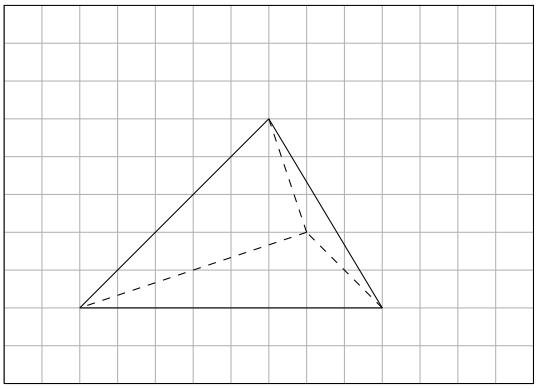

A tetrahedron.

b)

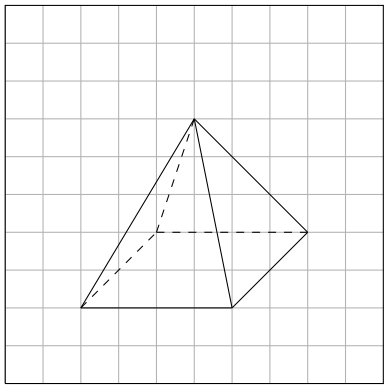

A pyramid.

c)

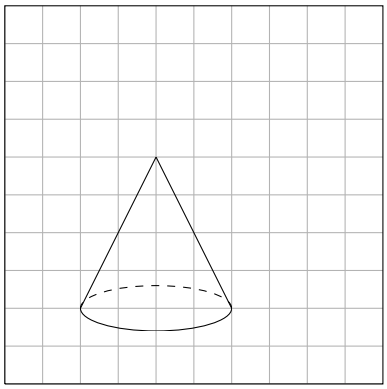

A cone.

d)

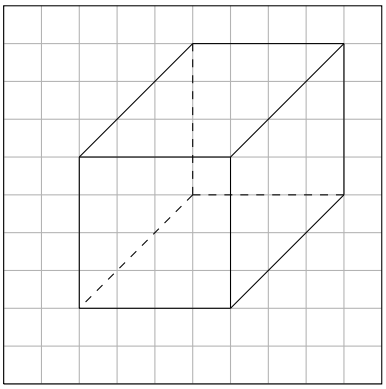

A cuboid.

2)

Quick: 9522

Draw a picture of the three-dimensional geometric shape in perspective.

a)

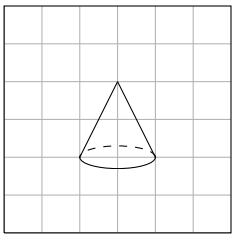

A cone.

b)

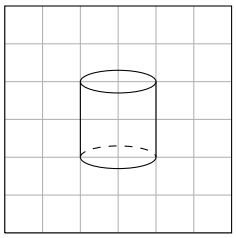

A cylinder.

c)

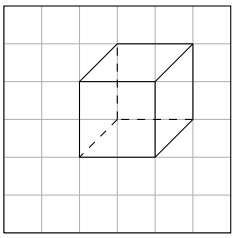

A cube.

d)

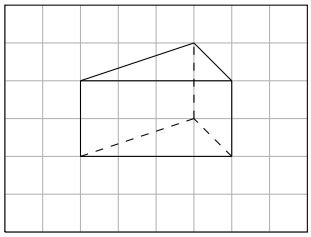

A prism.

3)

Quick: 9522

Draw a picture of the three-dimensional geometric shape in perspective.

a)

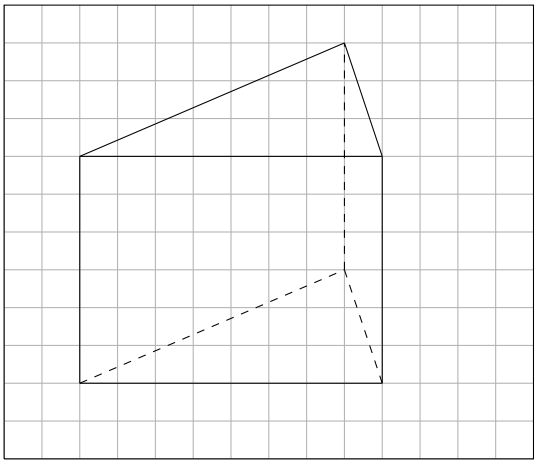

A prism.

b)

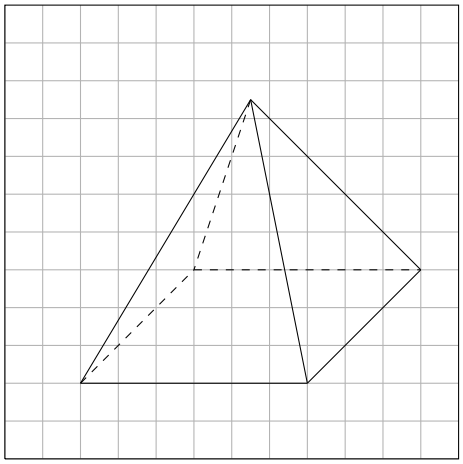

A pyramid.

4)

Quick: 9522

Draw a picture of the three-dimensional geometric shape in perspective.

a)

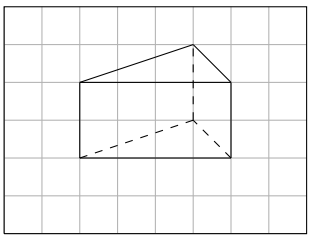

A prism.

b)

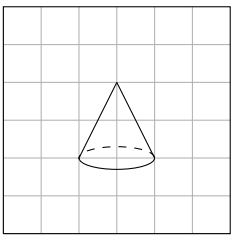

A cone.

c)

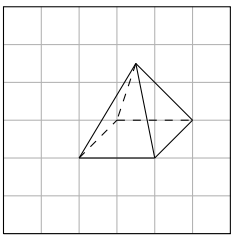

A pyramid.

d)

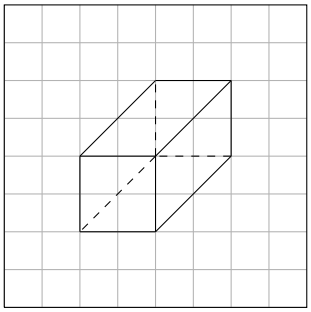

A cuboid.

e)

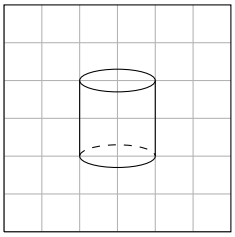

A cylinder.

f)

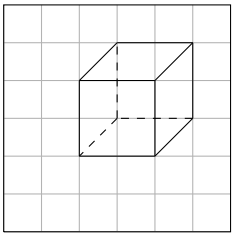

A cube.

Good Luck!