Worksheet

05/05/2020

Free on dw-math.com

Problem quickname: 9522

1)

Quick: 9522

Draw a picture of the three-dimensional geometric shape in perspective.

a)

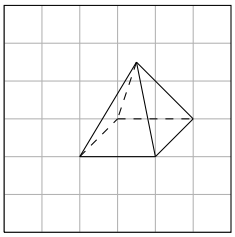

A pyramid.

b)

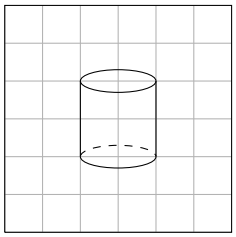

A cylinder.

c)

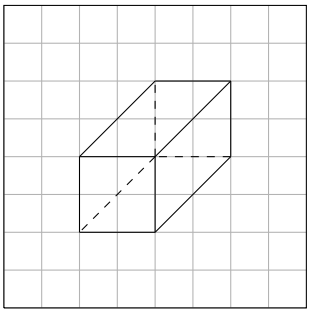

A cuboid.

d)

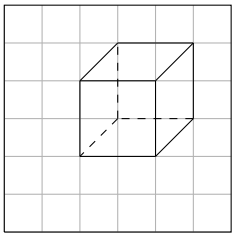

A cube.

2)

Quick: 9522

Draw a picture of the three-dimensional geometric shape in perspective.

a)

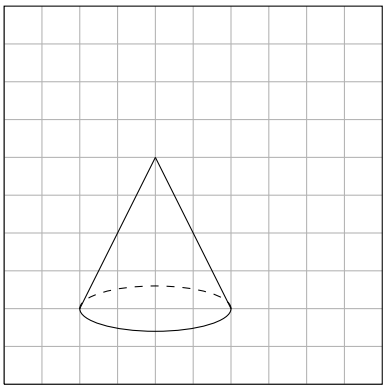

A cone.

b)

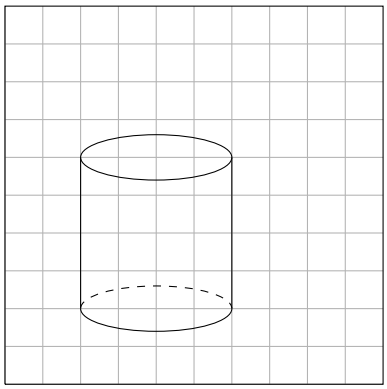

A cylinder.

c)

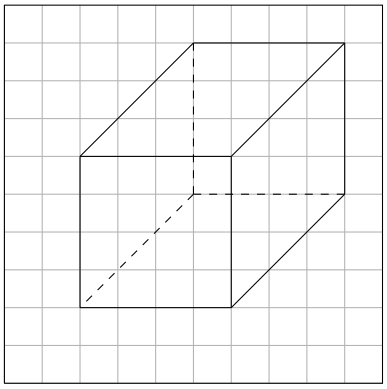

A cuboid.

d)

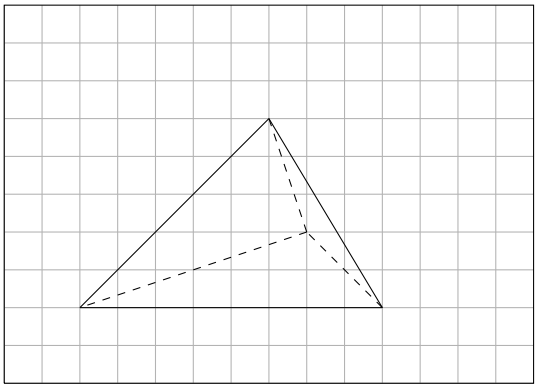

A tetrahedron.

3)

Quick: 9522

Draw a picture of the three-dimensional geometric shape in perspective.

a)

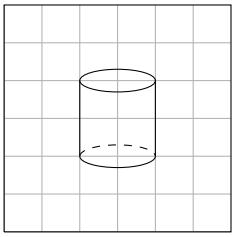

A cylinder.

b)

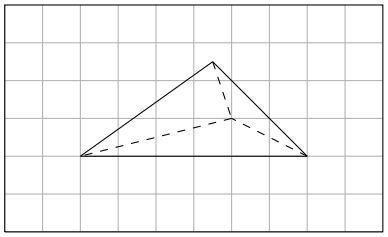

A tetrahedron.

c)

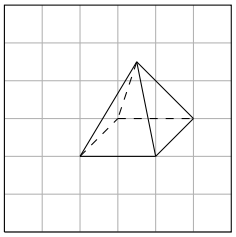

A pyramid.

d)

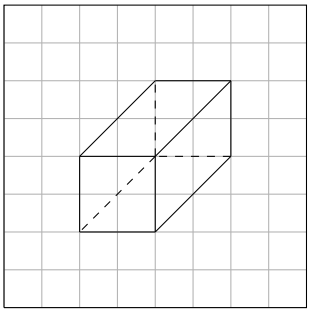

A cuboid.

4)

Quick: 9522

Draw a picture of the three-dimensional geometric shape in perspective.

a)

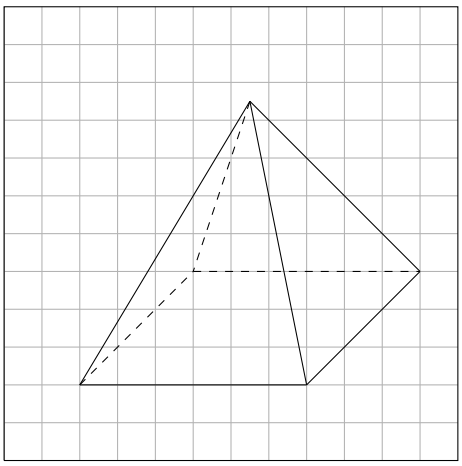

A pyramid.

b)

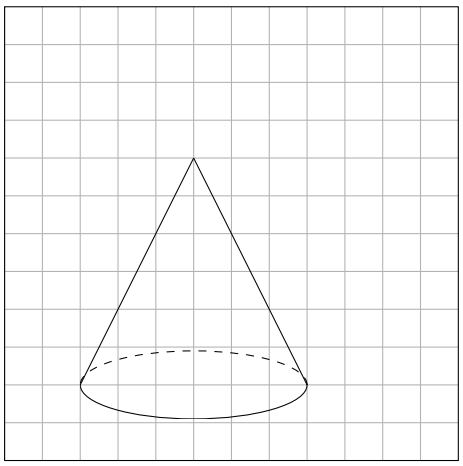

A cone.

Good Luck!