Worksheet

05/05/2020

Free on dw-math.com

Problem quickname: 9522

1)

Draw a picture of the three-dimensional geometric shape in perspective.

a) A cylinder. b) A pyramid. c) A cuboid. d) A cube.

e) A tetrahedron. f) A prism.

2)

Draw a picture of the three-dimensional geometric shape in perspective.

a)

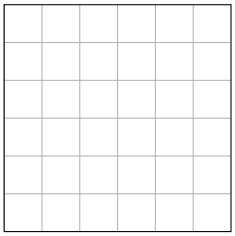

A pyramid.

b)

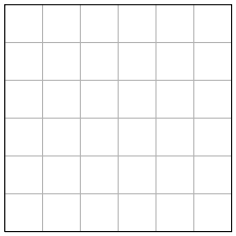

A cube.

c)

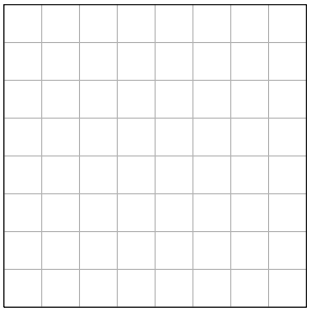

A cuboid.

d)

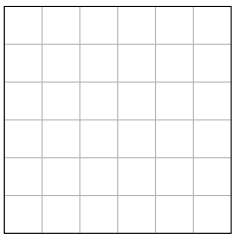

A cylinder.

3)

Draw a picture of the three-dimensional geometric shape in perspective.

a) A cylinder.

b) A tetrahedron.

c) A cone.

d) A prism.

4)

Draw a picture of the three-dimensional geometric shape in perspective.

a) A cube.

b) A tetrahedron.

c) A cylinder.

d) A prism.

Good Luck!