Worksheet

05/12/2020

Free on dw-math.com

Problem quickname: 2802

1)

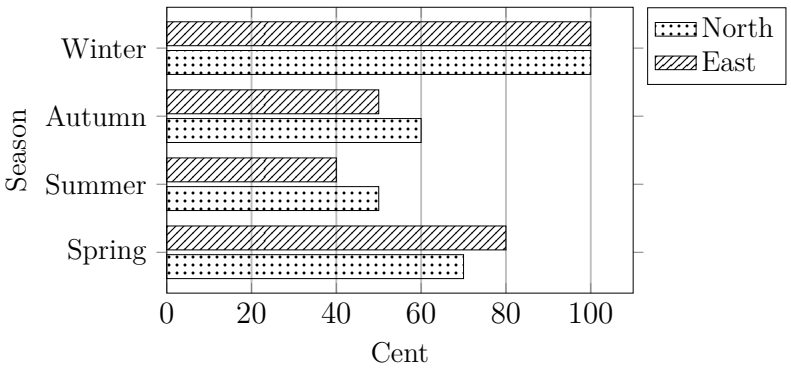

Read the numbers from the diagram to complete the table.

	Amount(Cent)	
Season	North	East
Spring	70	
Summer		
Autumn		
Winter		100

2)

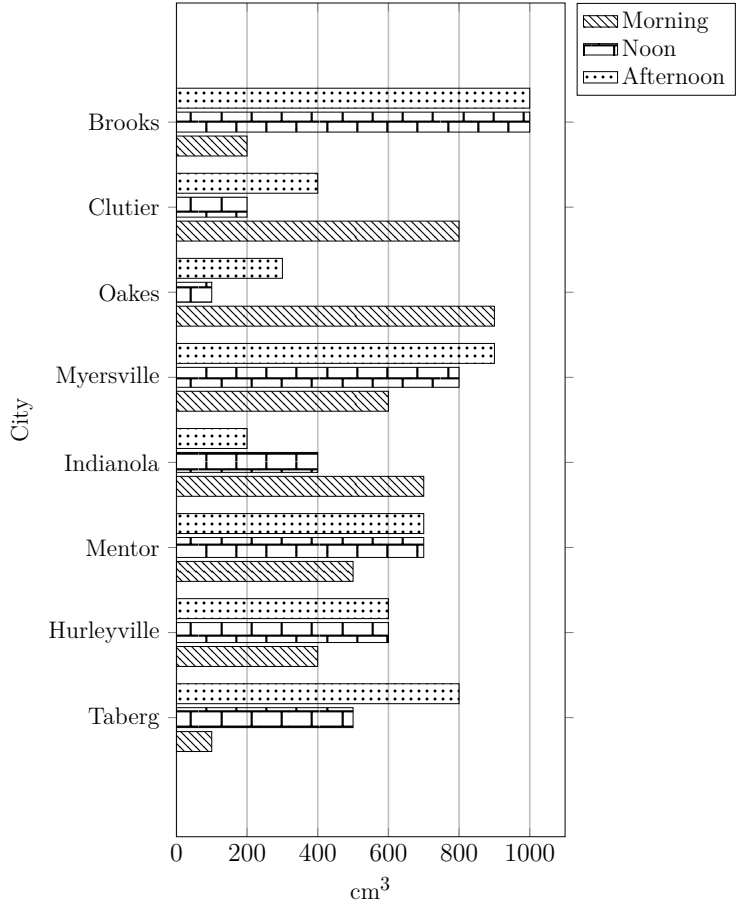

Read the numbers from the diagram to complete the table.

	Volume(cm^3)		
City	Morning	Noon	Afternoon
Taberg			
Hurleyville			
Mentor			
Indianola			
Myersville			
Oakes			
Clutier			
Brooks	200		

3)

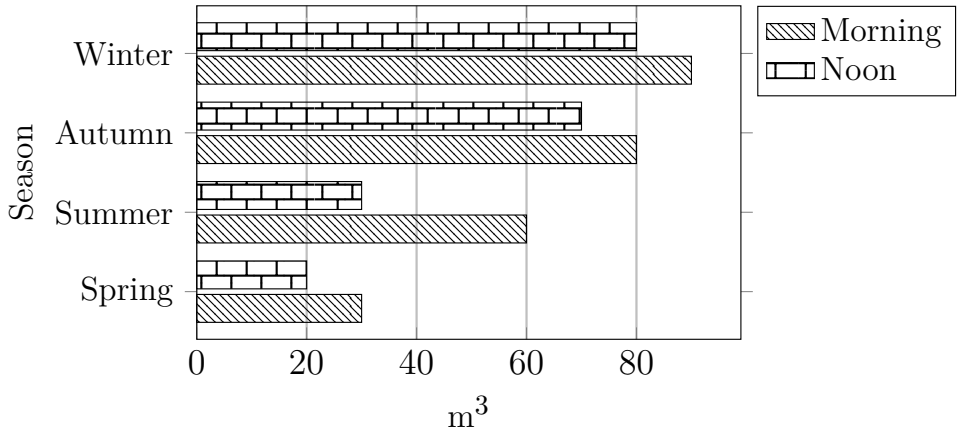

Create a table with headings. then put the values from the bar chart into the table.

4)

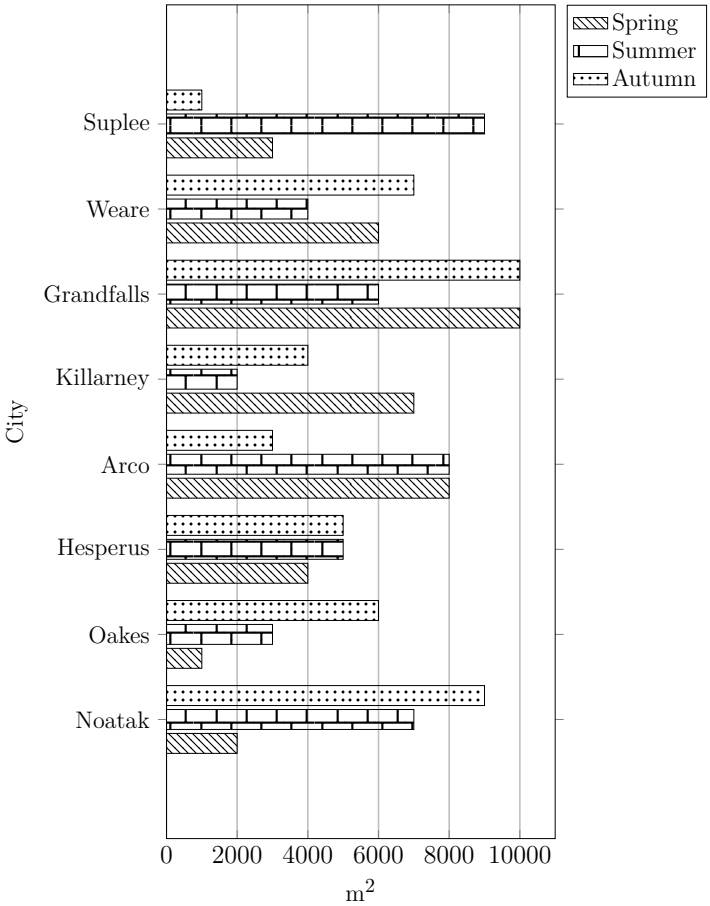

Read the numbers from the diagram to complete the table.

	Area(m^2)		
City	Spring	Summer	Autumn
Noatak			
Oakes			
Hesperus			
Arco			
Killarney			
Grandfalls			
Weare			
Suplee			

Spring
Summer
Autumn
Suplee
Weare
Grandfalls
Killarney
Arco
Hesperus
Oakes
Noatak
City
0
2000
4000
6000
8000
10000
m2

Good Luck!