Worksheet

07/25/2020

Free on dw-math.com

Problem quickname: 9302

1)

Use a compass and a ruler to construct the perpendicular bisector of the line $\overline{AB}$. Complete the drawing.

a)

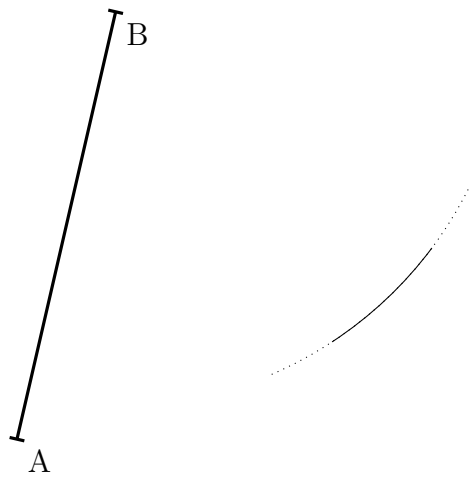

b)

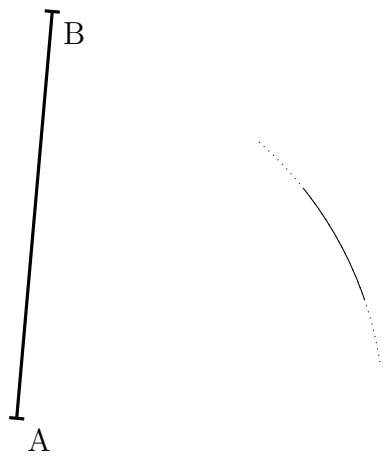

c)

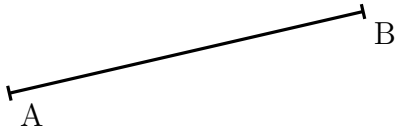

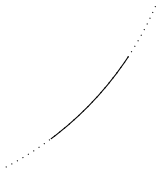

2)

Use a compass and a ruler to construct the perpendicular bisector of the line $\overline{AB}$. Complete the drawing.

a)

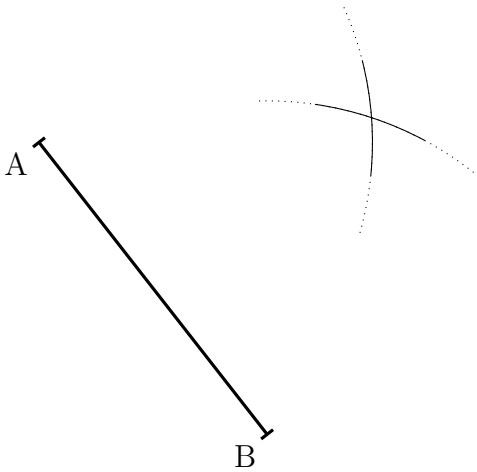

b)

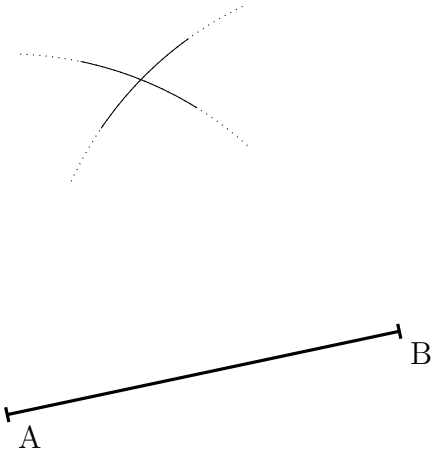

c)

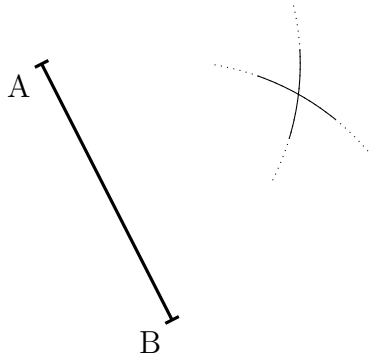

3)

Use a compass and a ruler to construct the perpendicular bisector of the line $\overline{AB}$.

a)

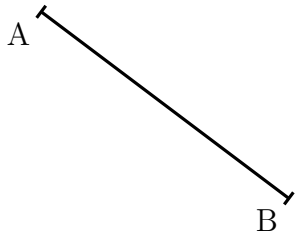

b)

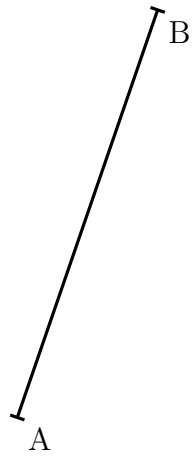

c)

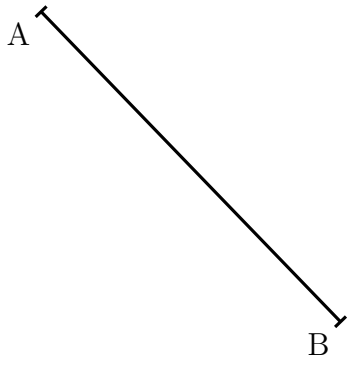

d)

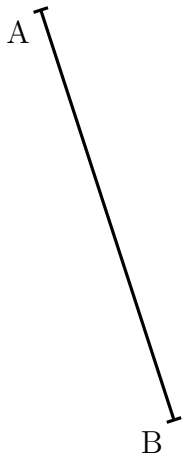

4)

Use a compass and a ruler to construct the perpendicular bisector of the line $\overline{AB}$.

Complete the drawing.

a)

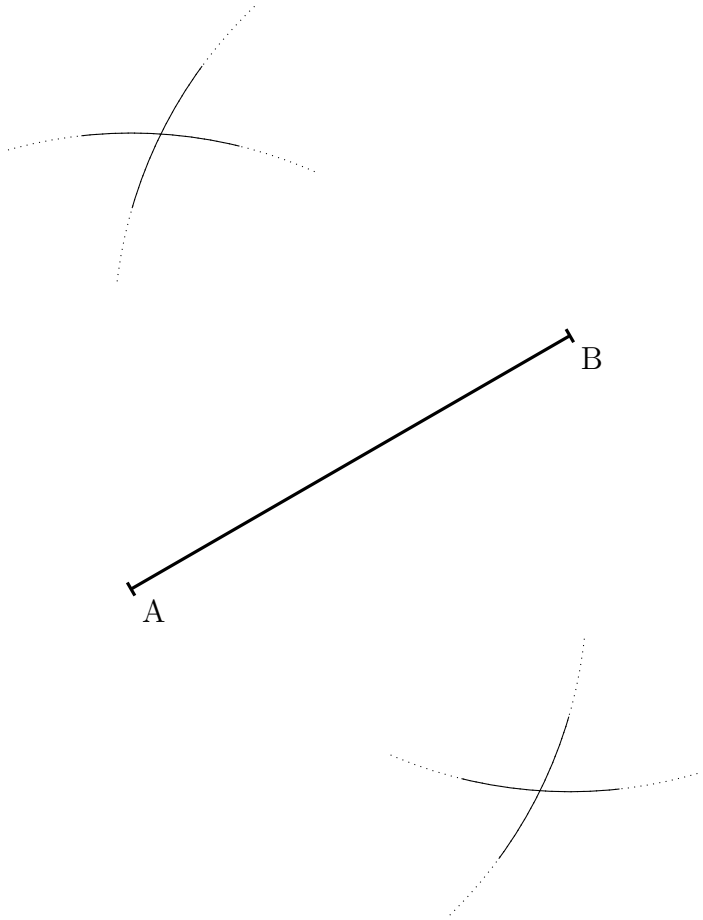

Good Luck!