Worksheet

09/08/2018

Free on dw-math.com

Problem quickname: 2915

1)

Calculate the area T of this triangle. Do this by drawing one of the heights at your choice and measure its length along with the length of the corresponding side.

a)

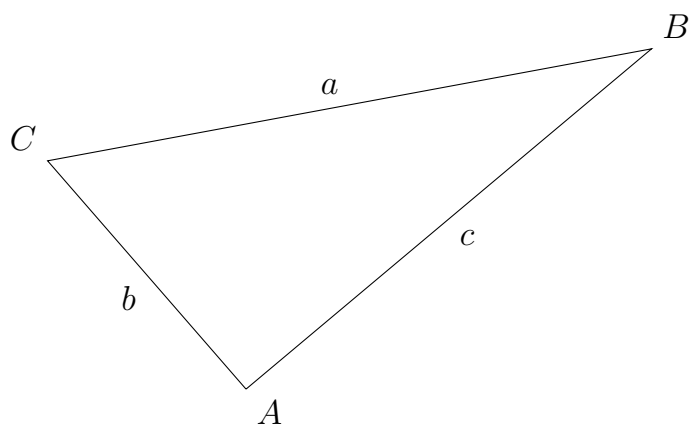

b)

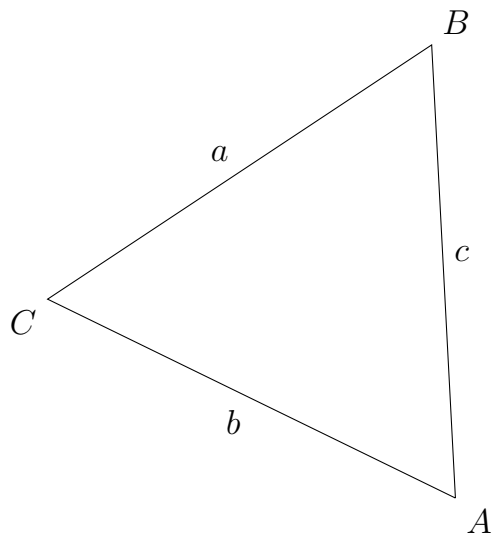

2)

Calculate the area T of this triangle. Do this by drawing one of the heights at your

choice and measure its length along with the length of the corresponding side.

a)

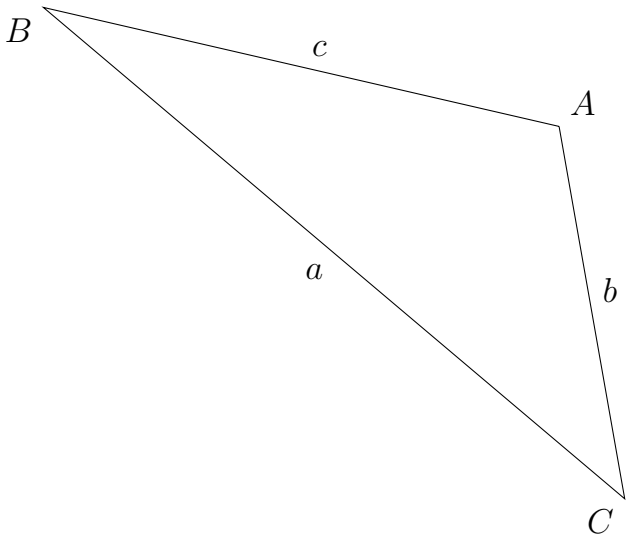

b)

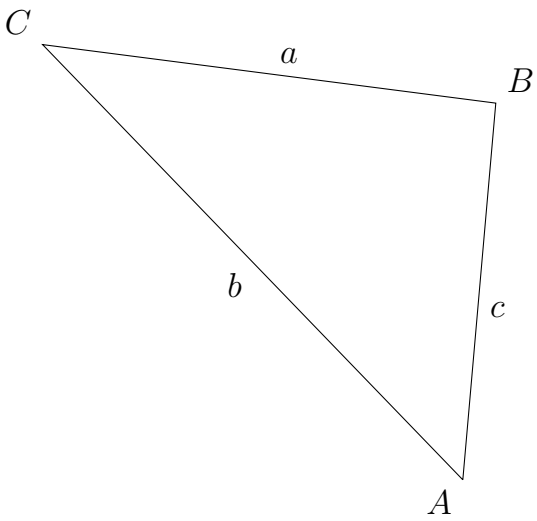

3)

Calculate the area T of this triangle. Do this by drawing one of the heights at your

choice and measure its length along with the length of the corresponding side.

a)

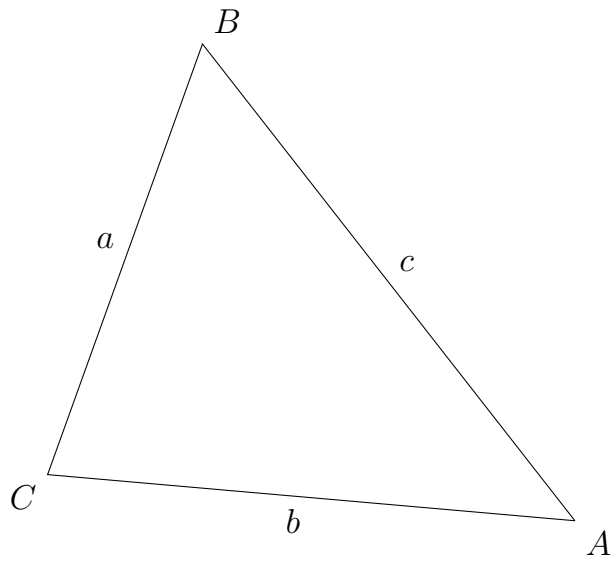

b)

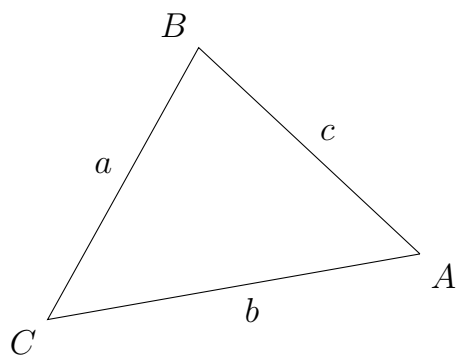

4)

Calculate the area T of this triangle. Do this by drawing one of the heights at your choice and measure its length along with the length of the corresponding side.

a)

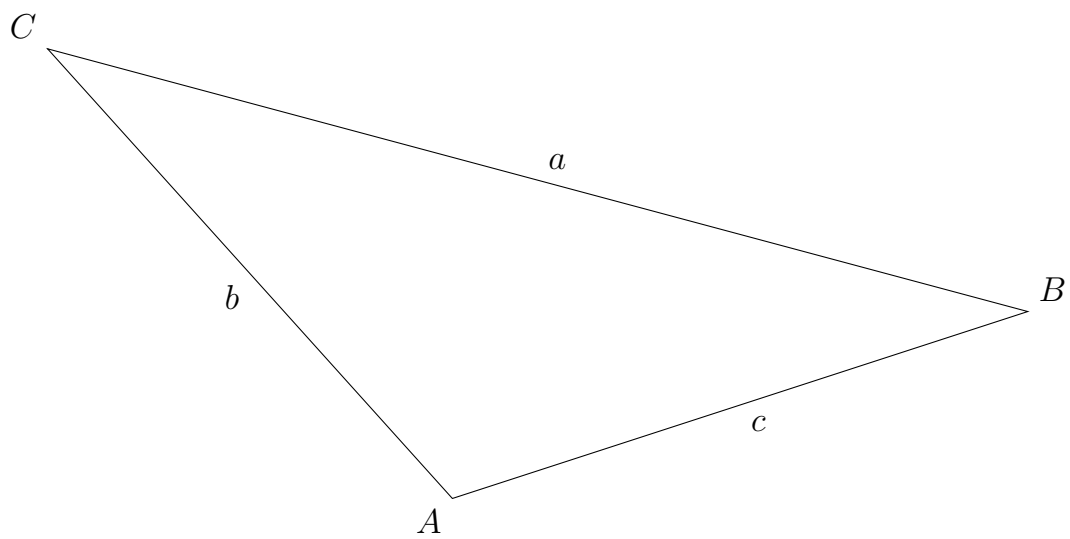

b)

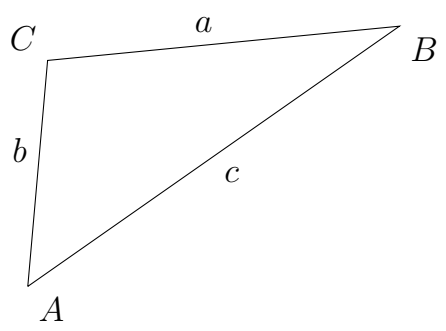

Good Luck!