Worksheet

06/06/2018

Free on dw-math.com

Problem quickname: 7920

1)

Quick: 7920

Rotate the shape as indicated about the point marked with a cross.

a)

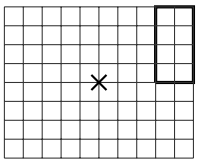

by 180 degrees

b)

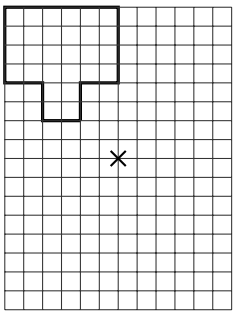

by 180 degrees

2)

Quick: 7920

Rotate the shape as indicated about the point marked with a cross.

a)

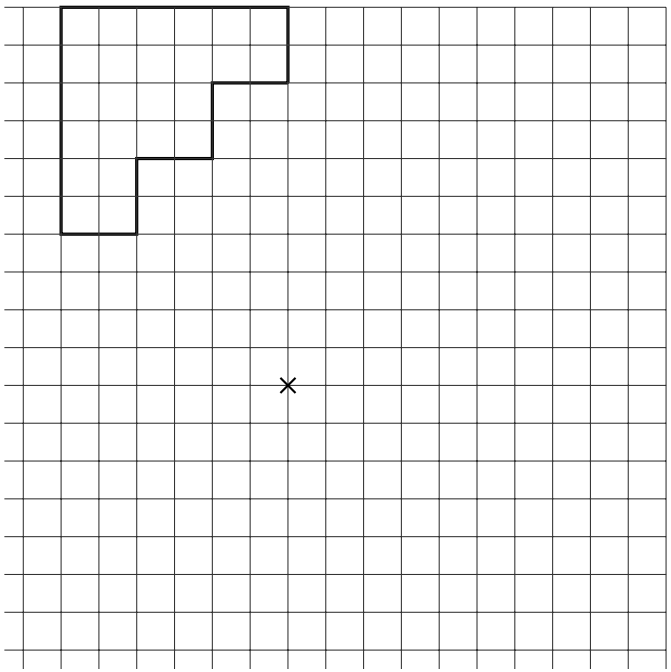

by 90 degrees

b)

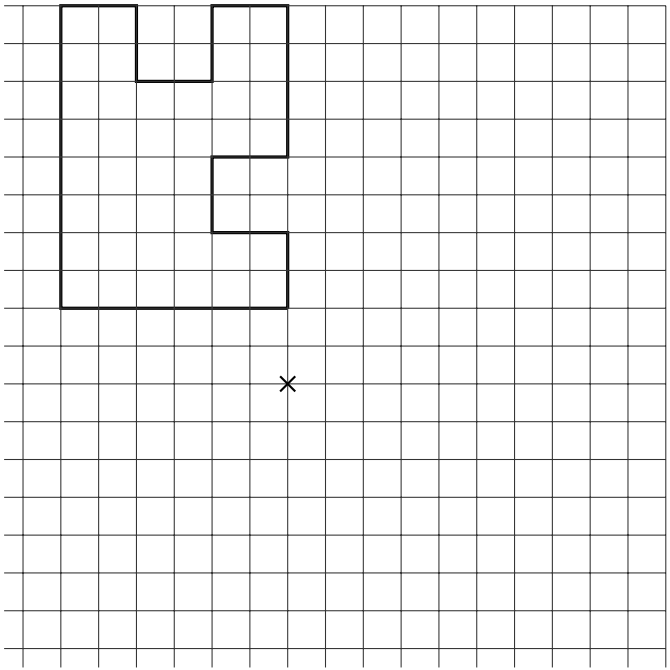

by 90 degrees

3)

Quick: 7920

Rotate the shape as indicated about the point marked with a cross.

a)

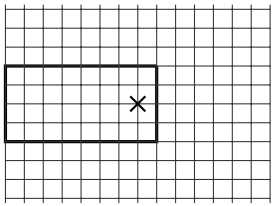

by 180 degrees

b)

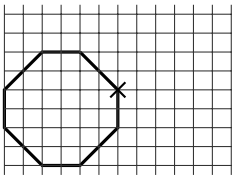

by 180 degrees

c)

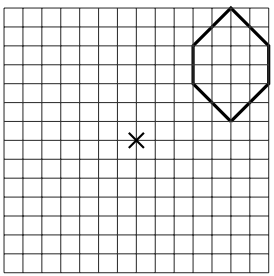

by 180 degrees

4)

Quick: 7920

Rotate the shape as indicated about the point marked with a cross.

a)

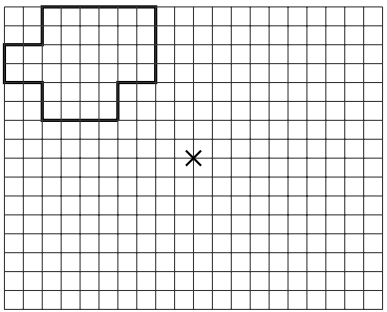

by 180 degrees

b)

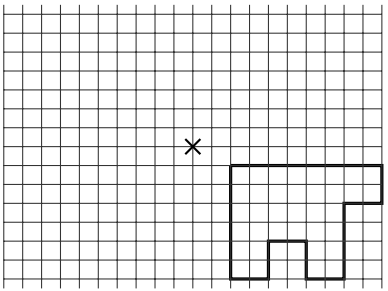

by 180 degrees

c) 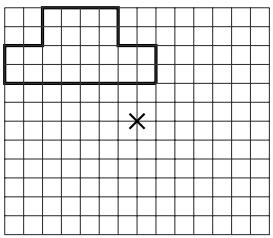

by 180 degrees

Good Luck!