Worksheet

06/22/2018

Free on dw-math.com

Problem quickname: 1011

1)

Which of these drawings are nets of cubes?

a)

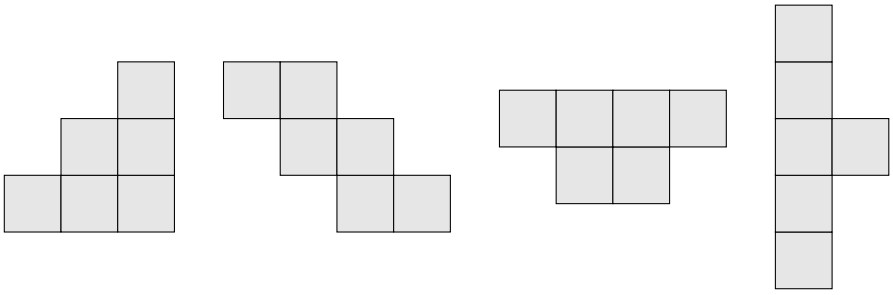

b)

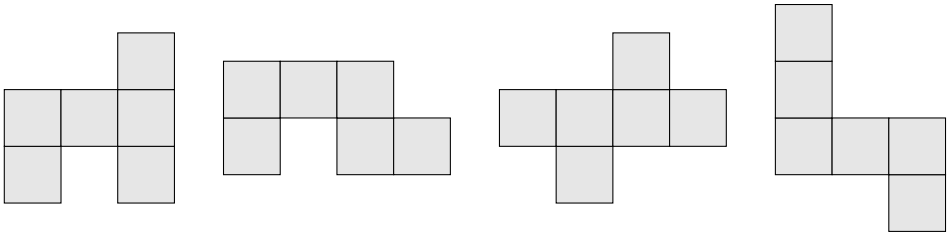

c)

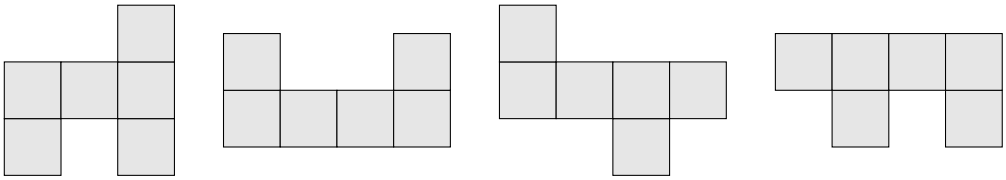

2)

Only one drawing is a net of a cube. Which one?

a)

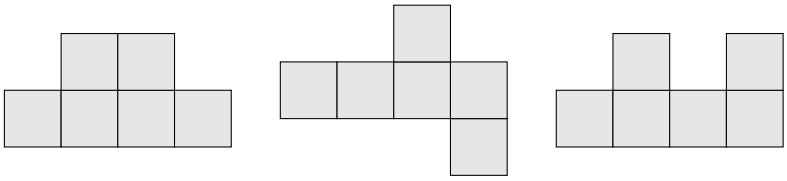

b)

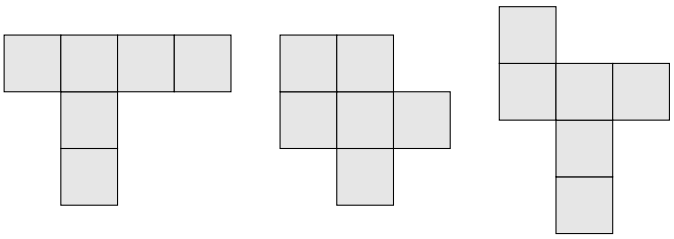

c)

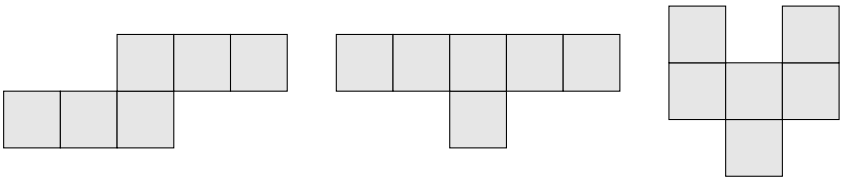

3)

Which of these drawings are nets of cubes?

a)

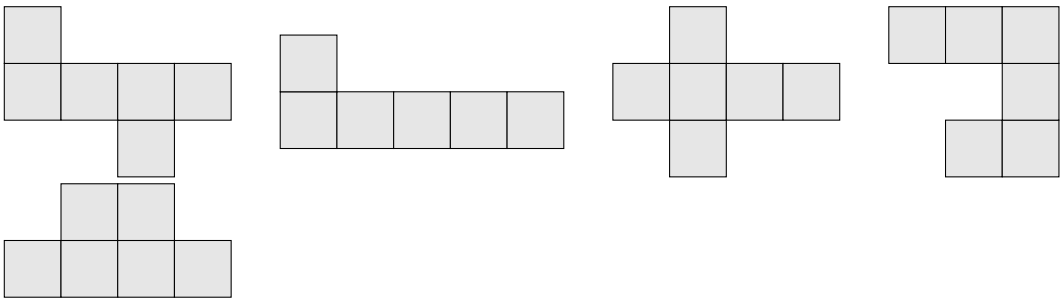

b)

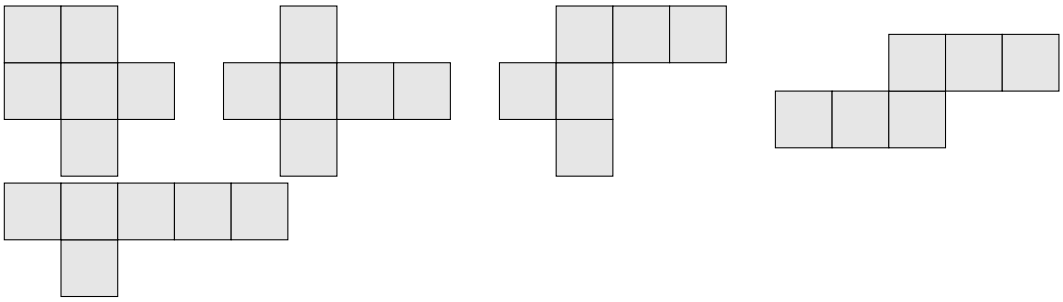

c)

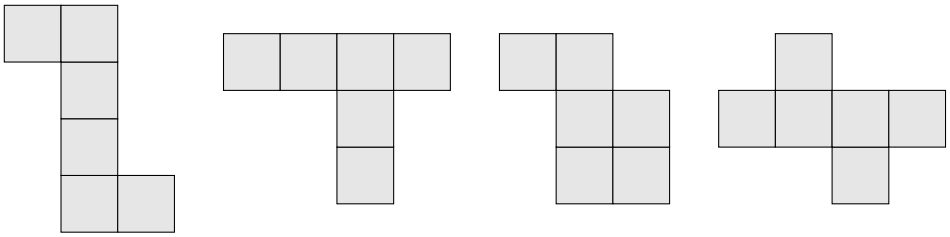

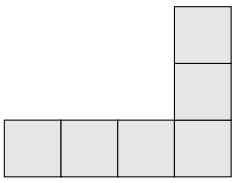

4)

Which of these drawings are nets of cubes?

a)

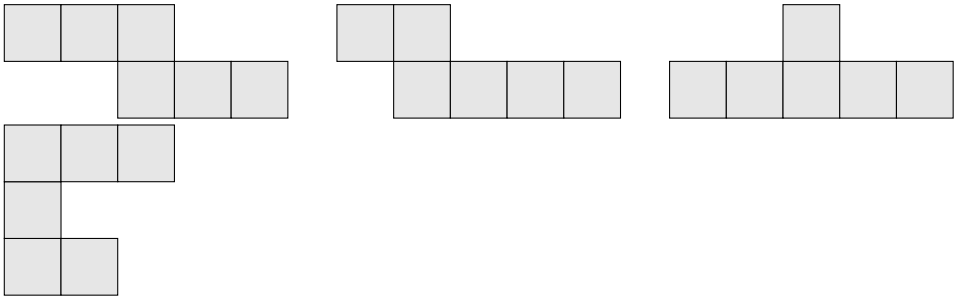

b)

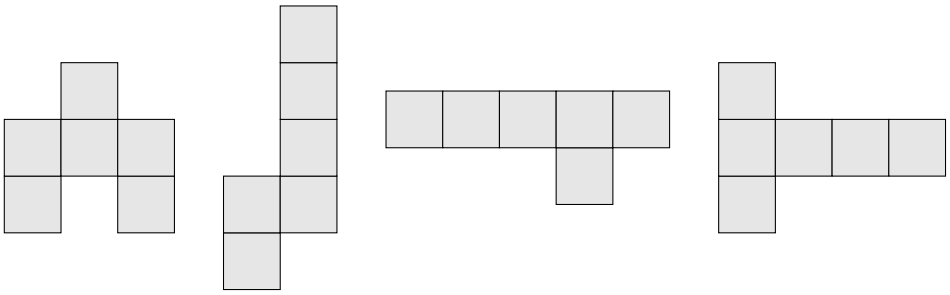

c)

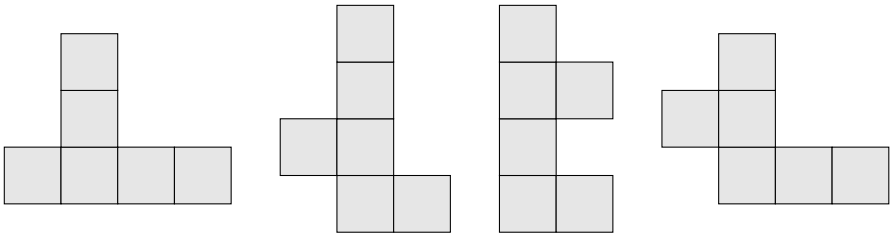

Good Luck!