Worksheet

05/04/2020

Free on dw-math.com

Problem quickname: 6382

1)

Match each angle on the left side to the correct type on the right side.

	Angle
A	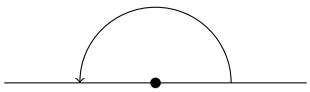
B	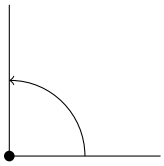
C	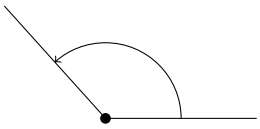
D	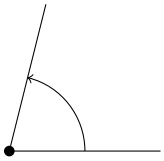

	Type
1	obtuse angle
2	acute angle
3	right angle
4	straight angle

2)

Match each angle on the left side to the correct type on the right side.

	Angle
A	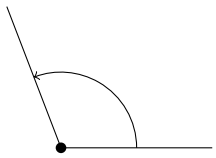
B	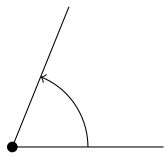
C	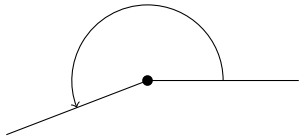
D	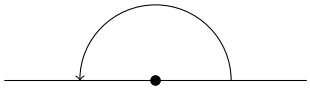

	Type
1	acute angle
2	reflex angle
3	straight angle
4	obtuse angle

3)

Match each angle on the left side to the correct type on the right side.

	Angle
A	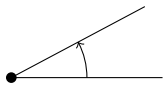
B	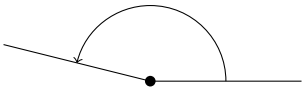
C	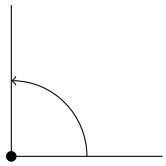
D	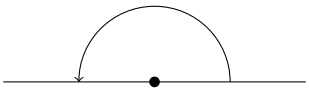

	Type
1	right angle
2	straight angle
3	obtuse angle
4	acute angle

4)

Match each angle on the left side to the correct type on the right side.

	Angle
A	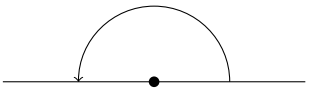
B	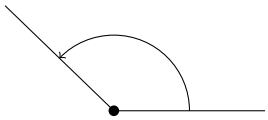
C	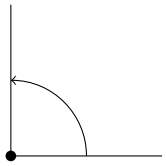

	Type
1	obtuse angle
2	right angle
3	straight angle

Good Luck!