Worksheet

06/22/2018

Free on dw-math.com

Problem quickname: 1011

1)

Quick: 1011

Only one drawing is a net of a cube. Which one?

a)

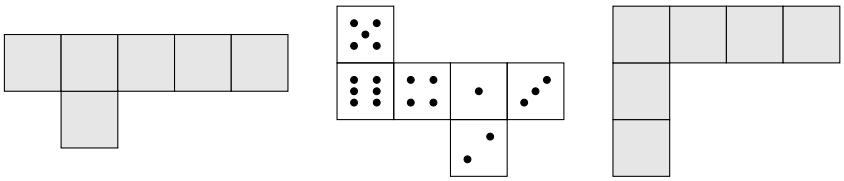

b)

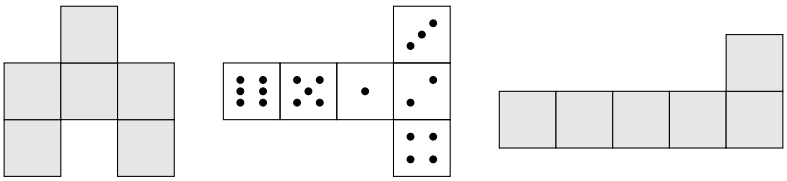

c)

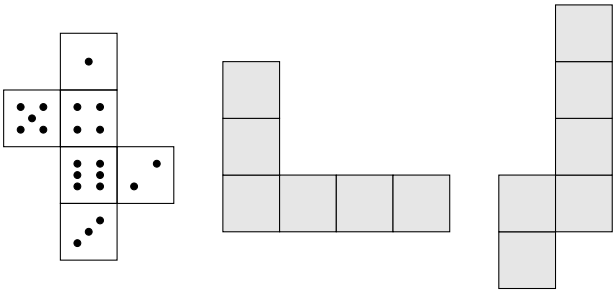

2)

Quick: 1011

Which of these drawings are nets of cubes?

a)

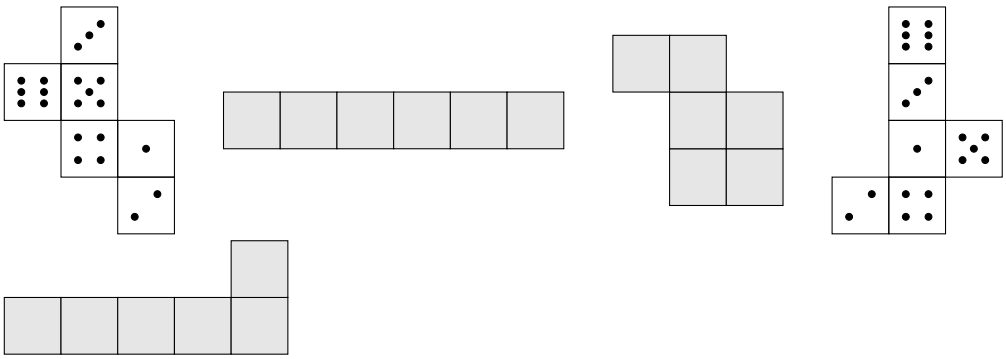

b)

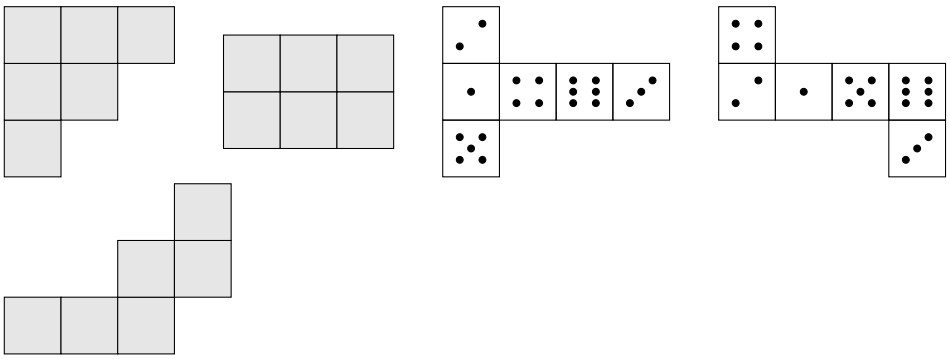

c)

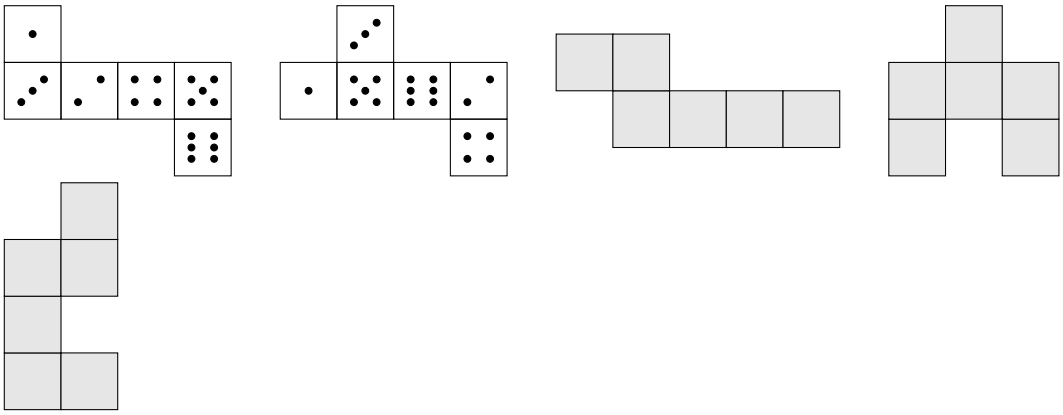

3)

Quick: 1011

Which of these drawings are nets of cubes?

a)

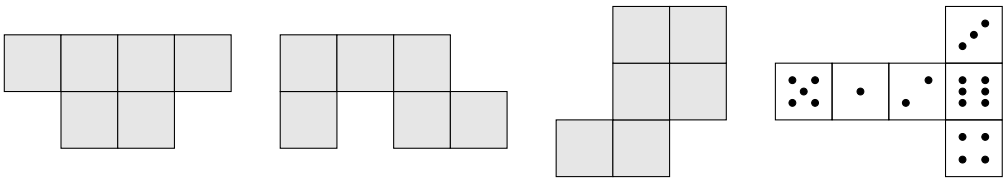

b)

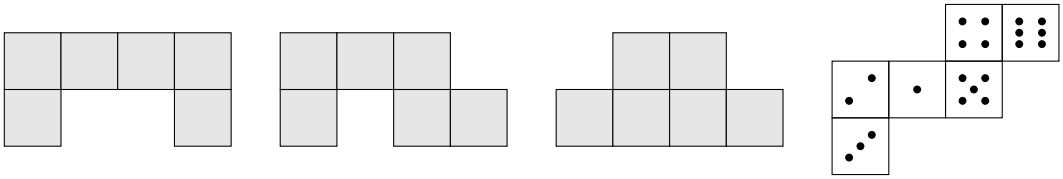

c) 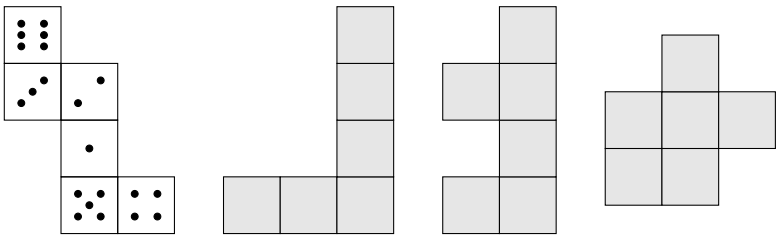

4)

Quick: 1011

Only one drawing is a net of a cube. Which one?

a) 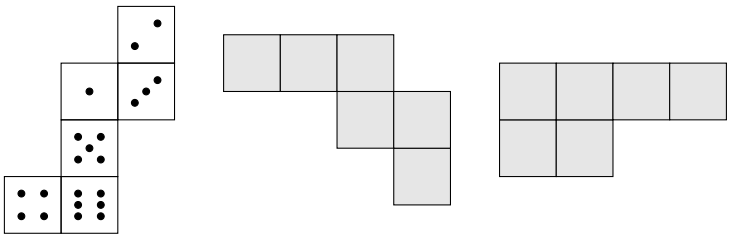

b) 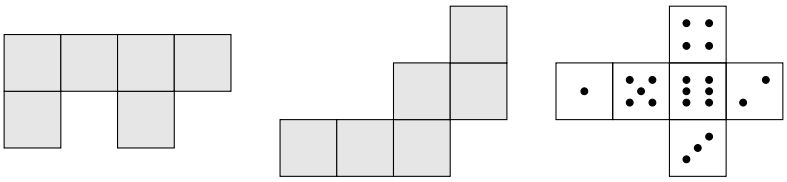

c) 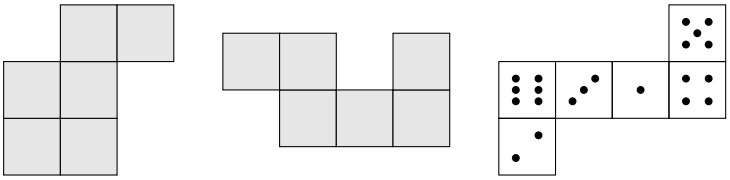

Good Luck!