Worksheet

05/04/2020

Free on dw-math.com

Problem quickname: 6382

1)

Match each angle on the left side to the correct type on the right side.

	Angle
A	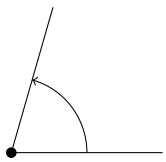
B	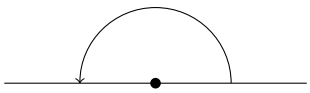
C	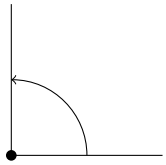
D	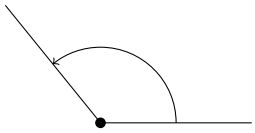

	Type
1	obtuse angle
2	right angle
3	acute angle
4	straight angle

2)

Match each angle on the left side to the correct type on the right side.

	Angle
A	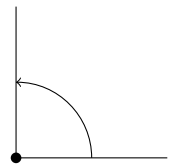
B	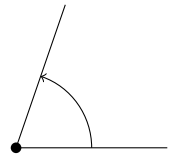
C	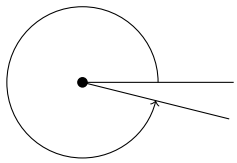

	Type
1	acute angle
2	reflex angle
3	right angle

3)

Match each angle on the left side to the correct type on the right side.

	Angle
A	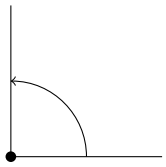
B	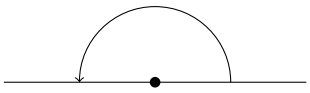
C	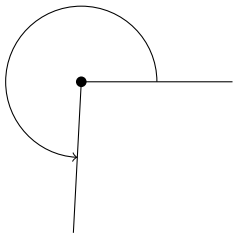

	Type
1	reflex angle
2	right angle
3	straight angle

4)

Match each angle on the left side to the correct type on the right side.

	Angle
A	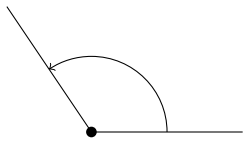
B	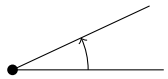
C	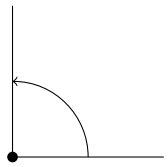

	Type
1	acute angle
2	right angle
3	obtuse angle

Good Luck!