Worksheet

08/28/2018

Free on dw-math.com

Problem quickname: 9802

1)

Quick: 9802

Which two of these shapes can be made to match one another by rotation and reflection?

a) 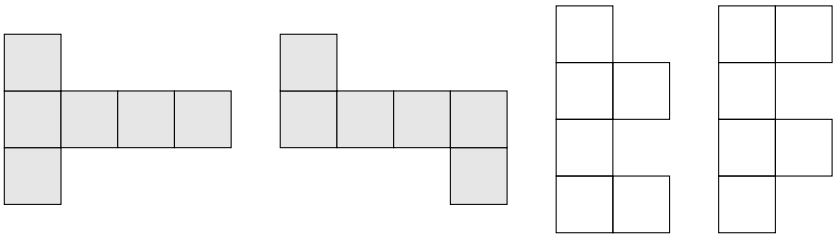

2)

Quick: 9802

Which two of these shapes can be made to match one another by rotation and reflection?

a) 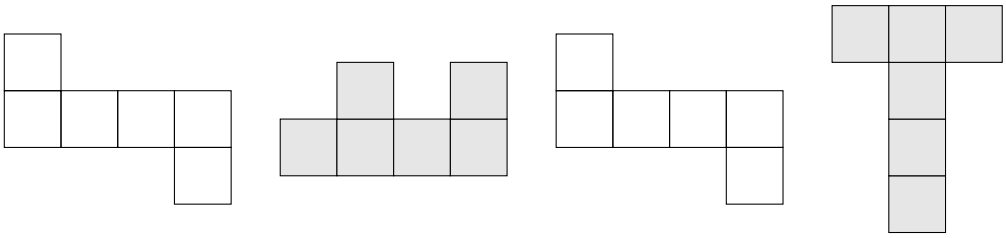

b) 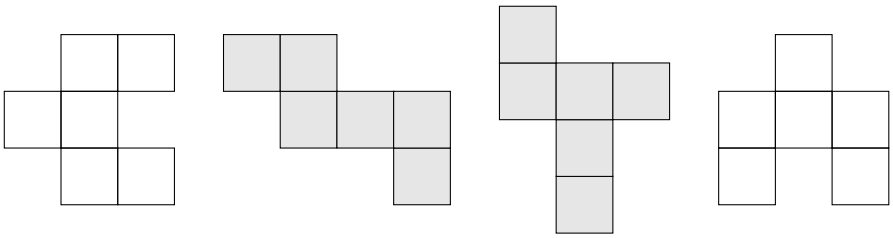

c) 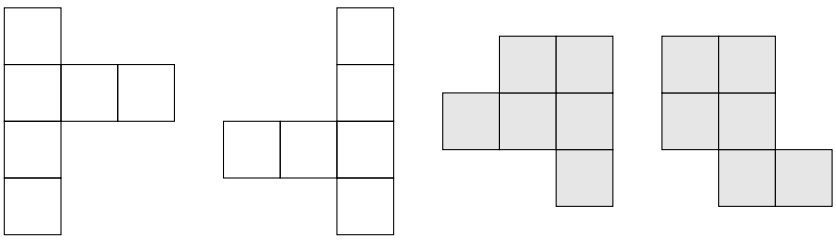

3)

Quick: 9802

Which two of these shapes can be made to match one another by rotation and reflection?

a) 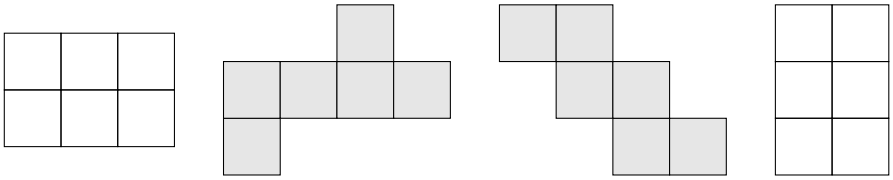

4)

Quick: 9802

Which two of these shapes can be made to match one another by rotation and reflection?

a) 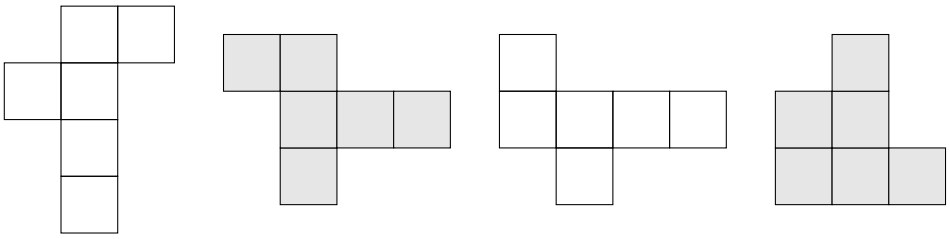

b) 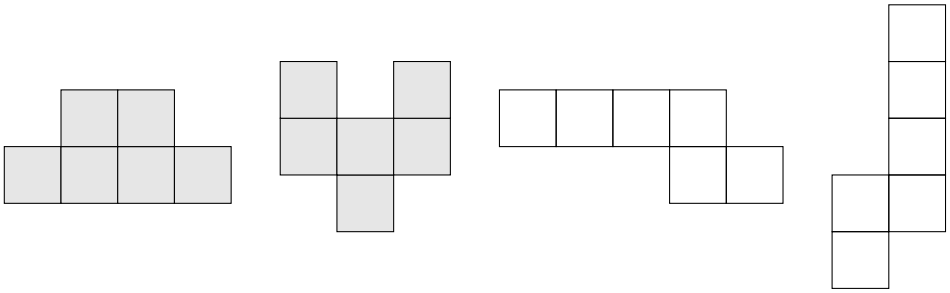

c) 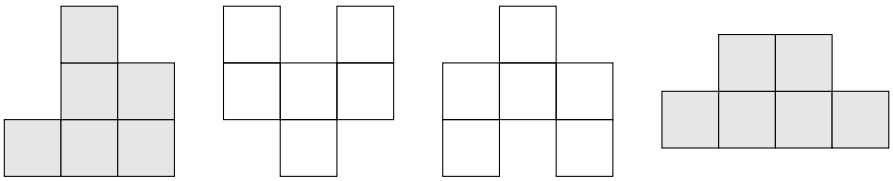

Good Luck!