Worksheet

06/22/2018

Free on dw-math.com

Problem quickname: 6084

1)

These are all cube nets. After folding it into a cube, which side will be opposite of the grey side?

a) 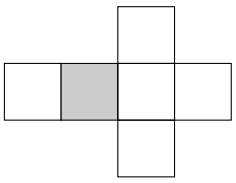

b) 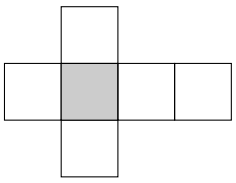

c) 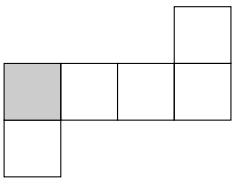

d) 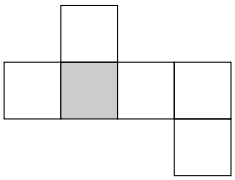

e) 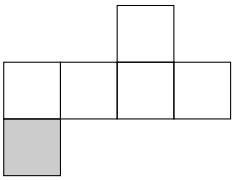

f) 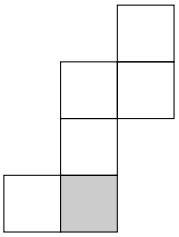

g) 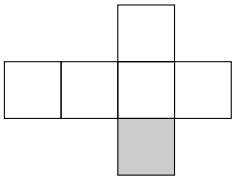

h) 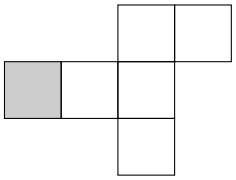

i) 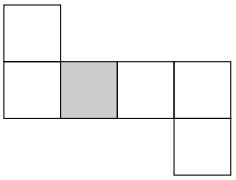

j) 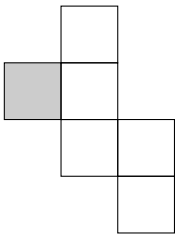

2)

These are all cube nets. After folding it into a cube, which side will be opposite of the

grey side?

a) 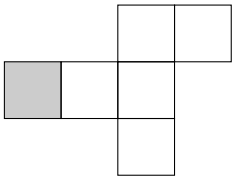

b) 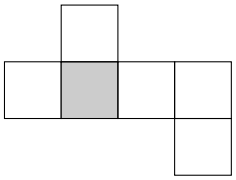

c) 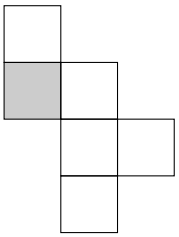

d) 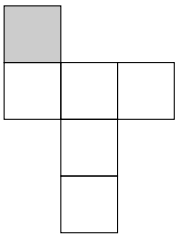

e) 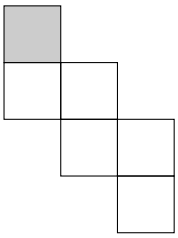

f) 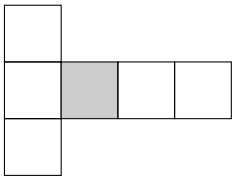

g) 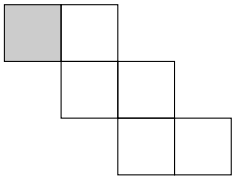

h) 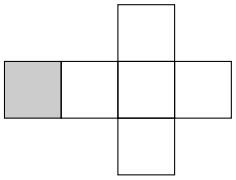

i) 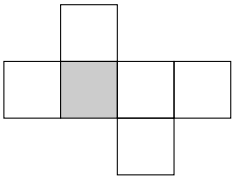

j) 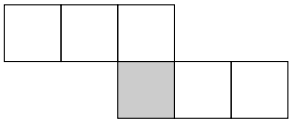

3)

These are all cube nets. After folding it into a cube, which side will be opposite of the grey side?

a) 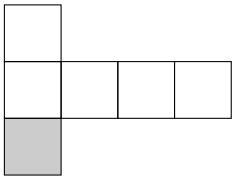

b) 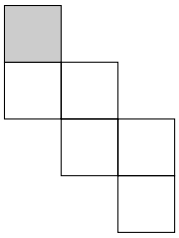

c) 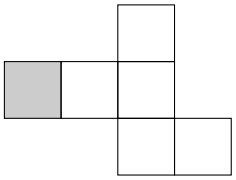

d) 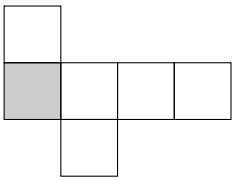

e) 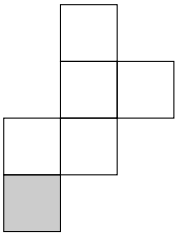

f) 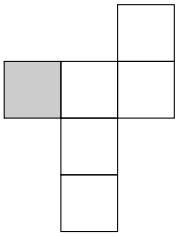

g) 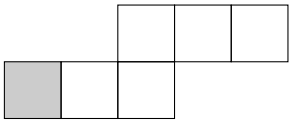

h) 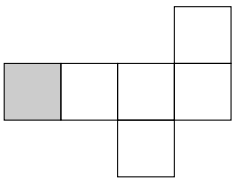

i) 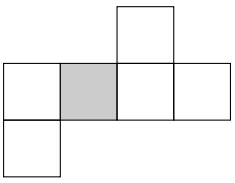

j) 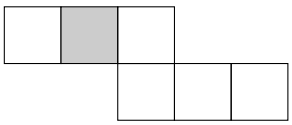

4)

These are all cube nets. After folding it into a cube, which side will be opposite of the grey side?

a) 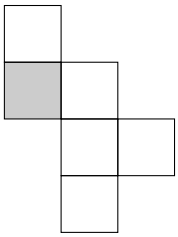

b) 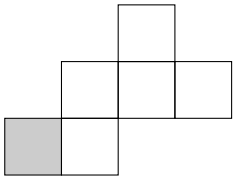

c) 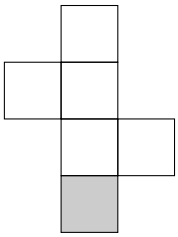

d) 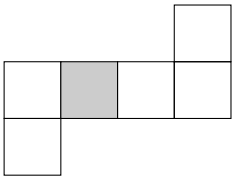

e) 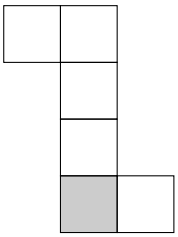

f) 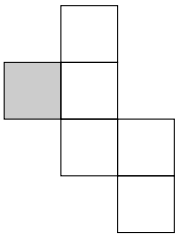

g) 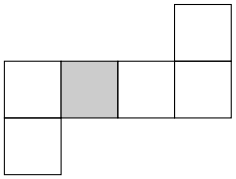

h) 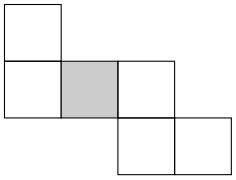

i) 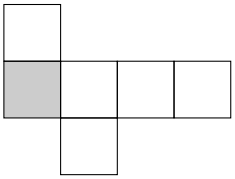

j) 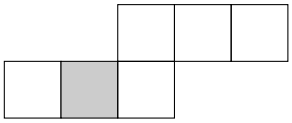

Good Luck!