Worksheet

08/28/2018

Free on dw-math.com

Problem quickname: 9802

1)

Which two of these shapes can be made to match one another by rotation and reflection?

a)

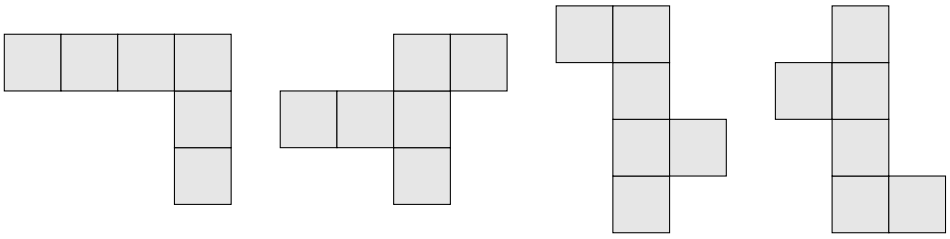

2)

Which two of these shapes can be made to match one another by rotation and reflection?

a)

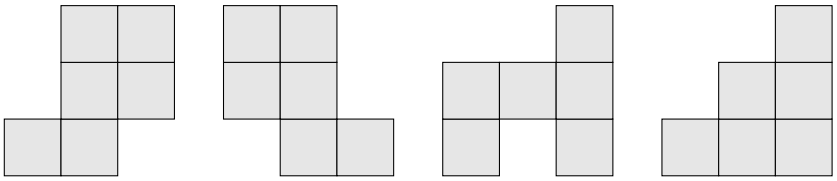

b)

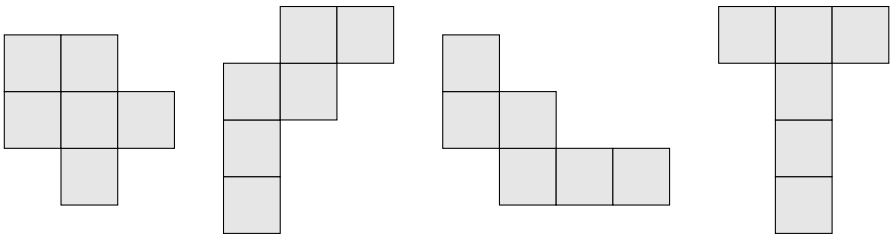

c)

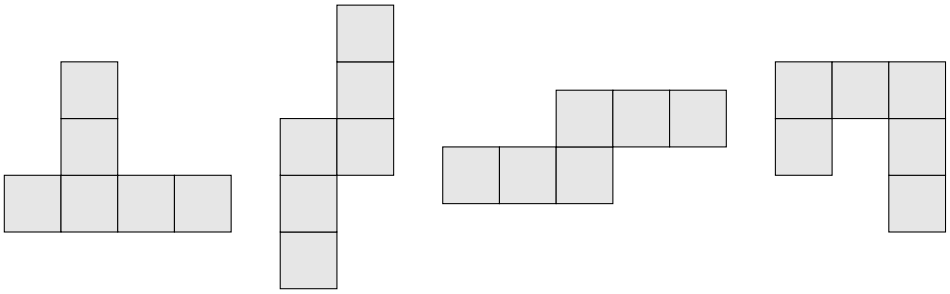

3)

Which two of these shapes can be made to match one another by rotation and reflection?

a) 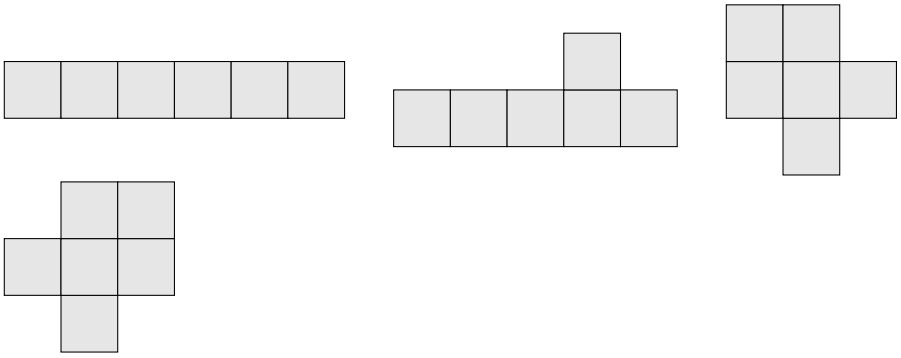

4)

Which two of these shapes can be made to match one another by rotation and reflection?

a) 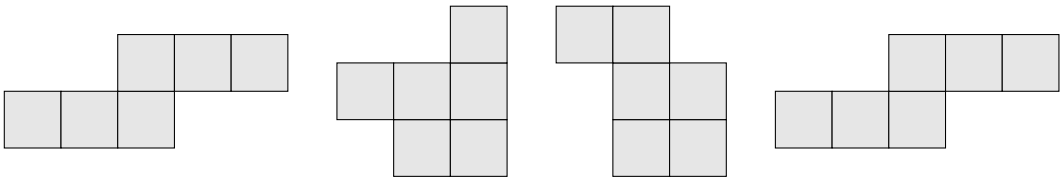

b) 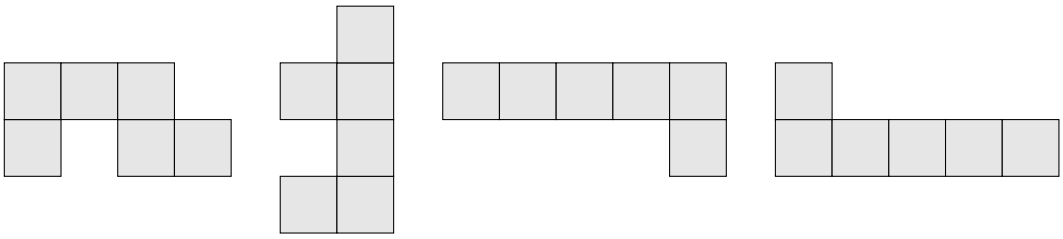

c) 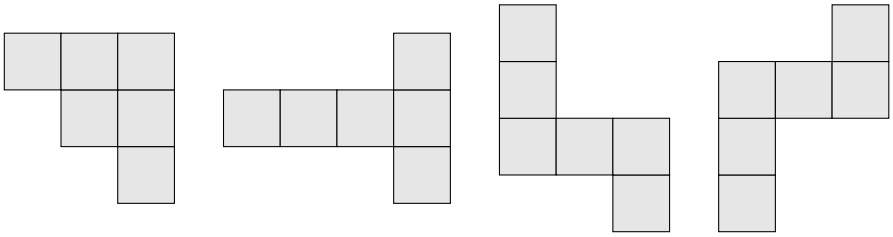

Good Luck!