Worksheet

02/22/2020

Free on dw-math.com

Problem quickname: 7761

1)

Only two shapes have point symmetry. Which ones?

a)

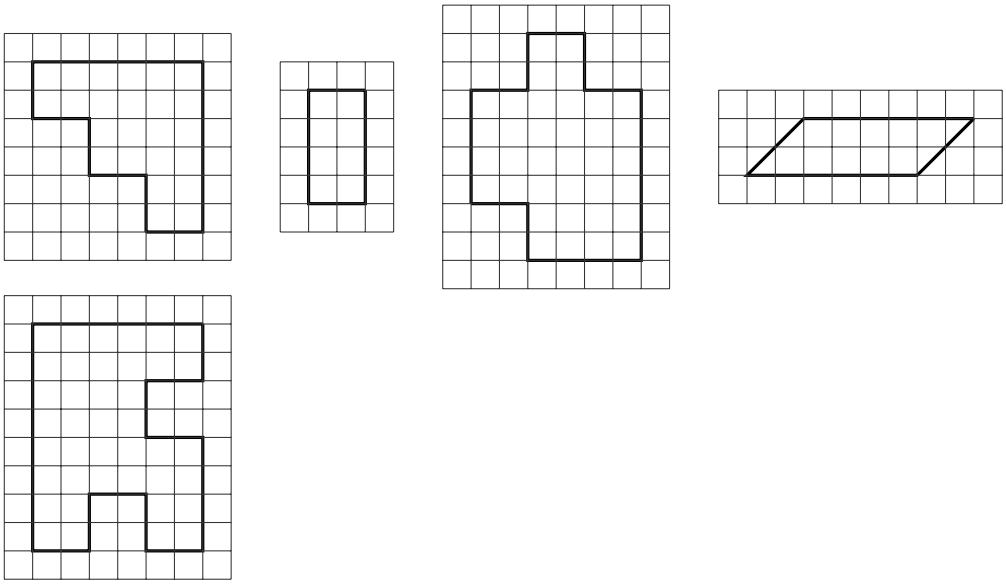

b)

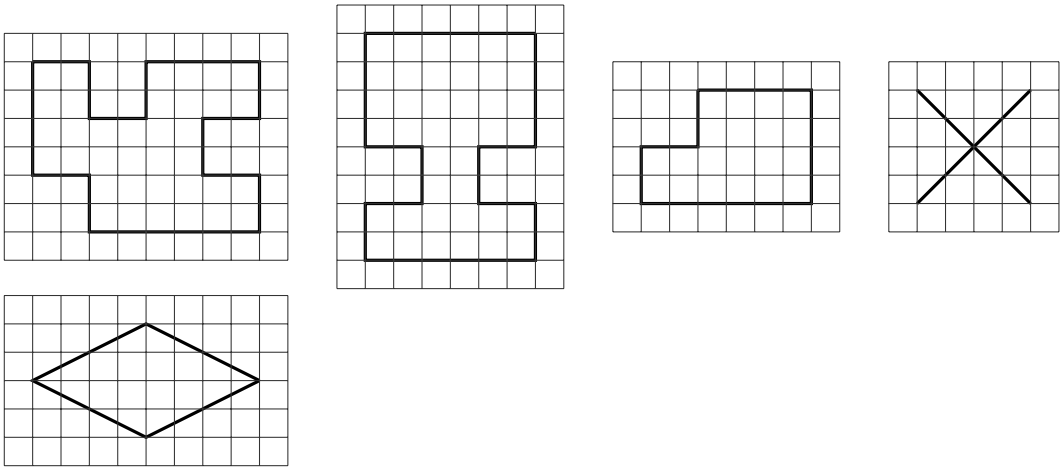

c)

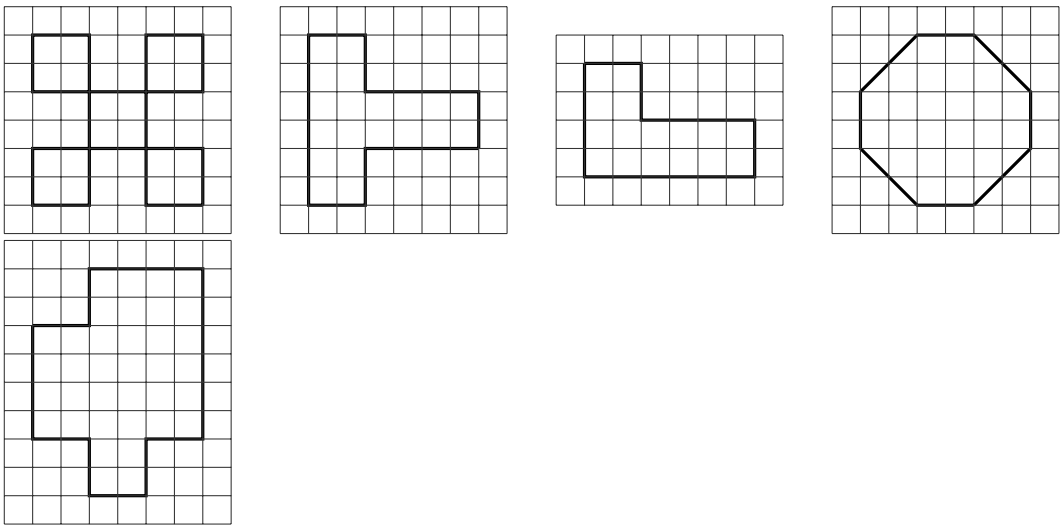

2)

Only three shapes have point symmetry. Which ones?

a)

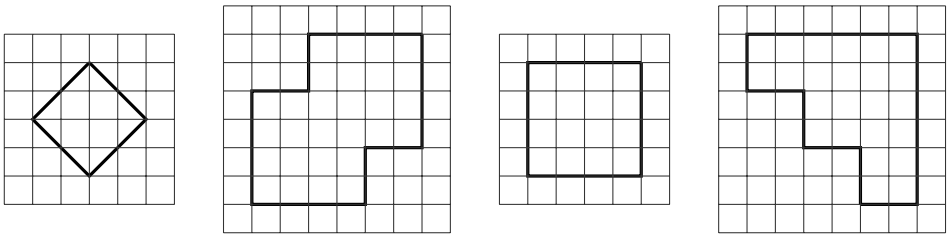

b)

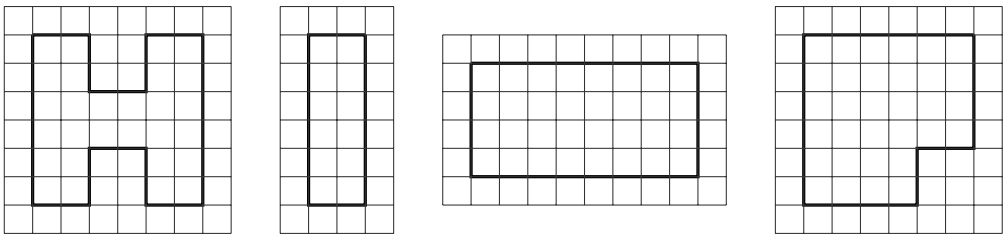

c)

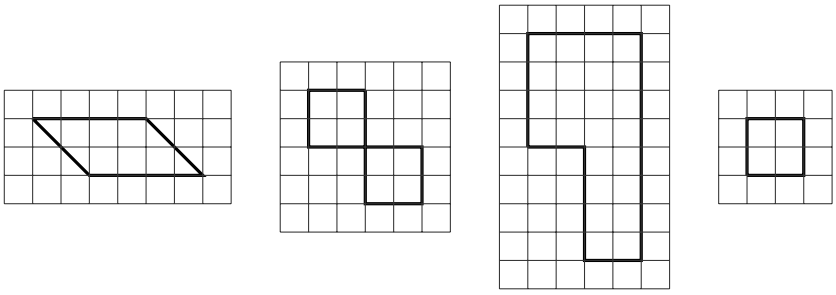

3)

Only one shape has mirror symmetry. Which one?

a)

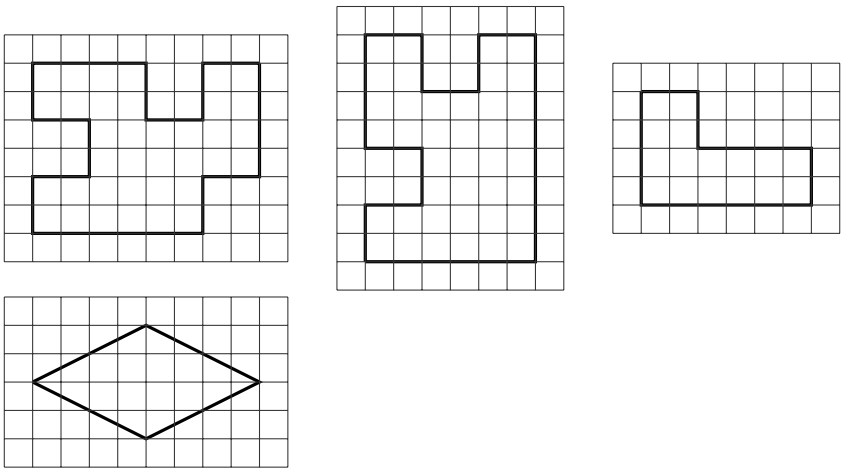

b)

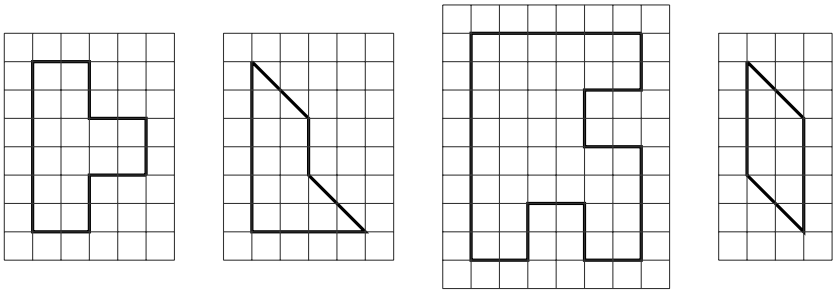

c)

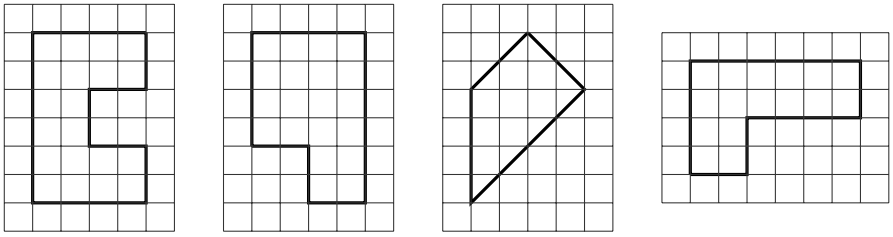

4)

Which of these shapes have point symmetry?

a)

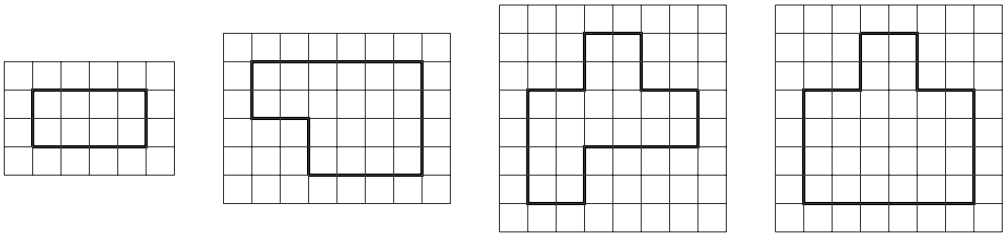

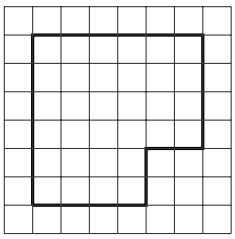

b)

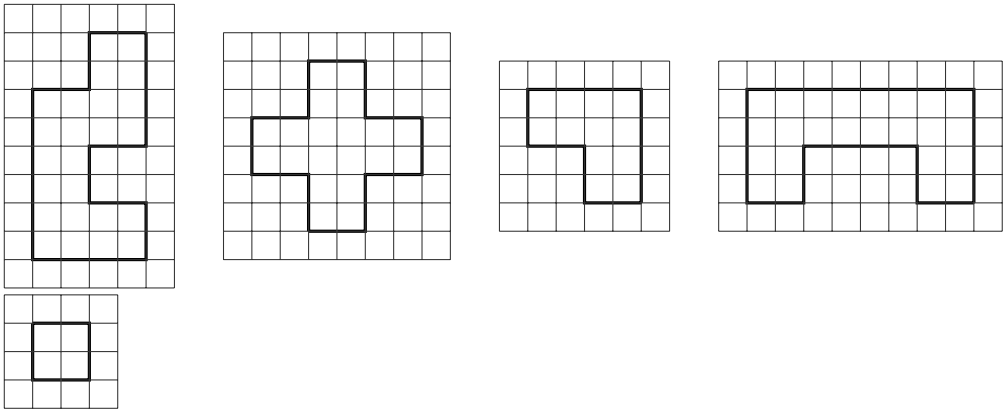

c)

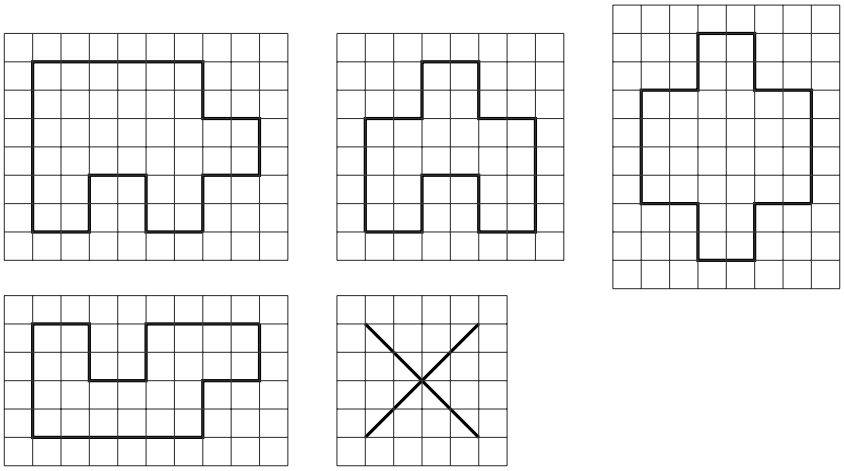

Good Luck!