Worksheet

10/22/2019

Free on dw-math.com

Problem quickname: 5302

1)

Pick the shape with the smallest area and the shape with the largest area.

a)

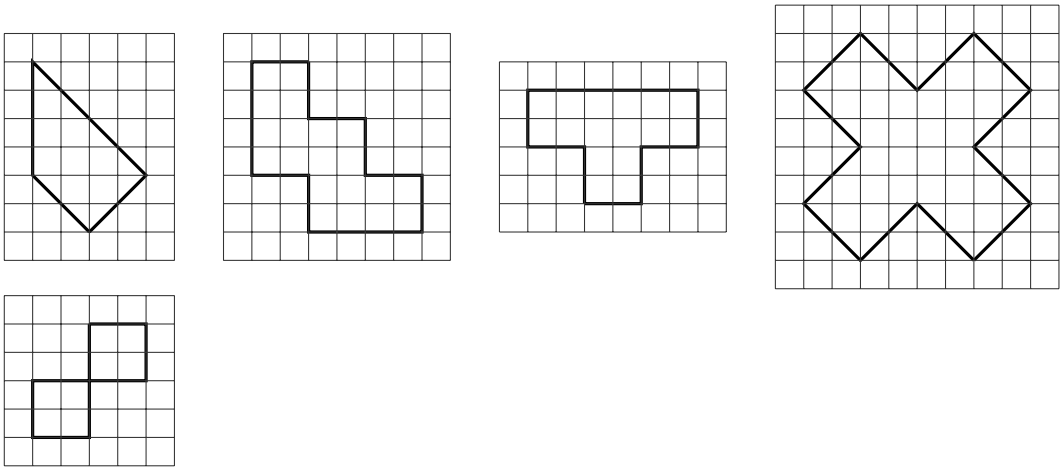

2)

Pick the shape with the smallest area and the shape with the largest area.

a)

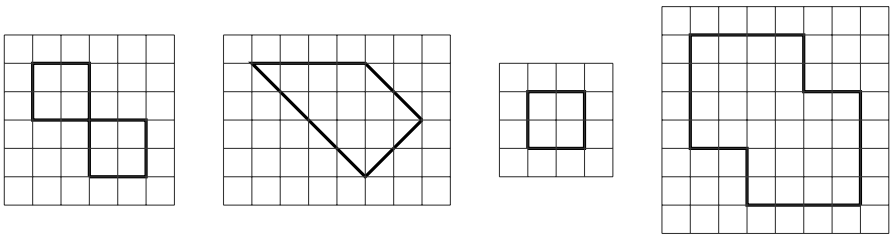

b)

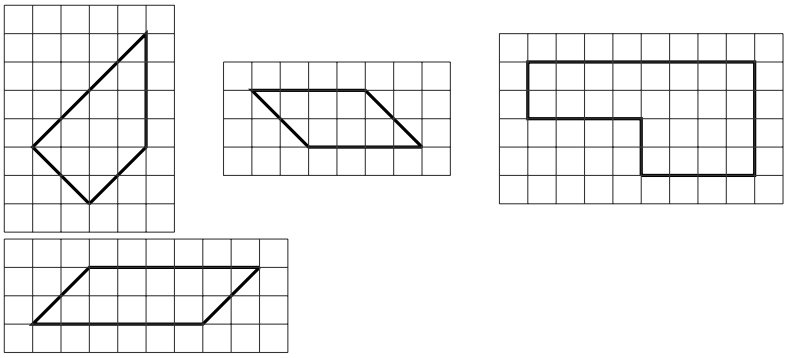

3)

Pick the shape with the smallest area and the shape with the largest area.

a)

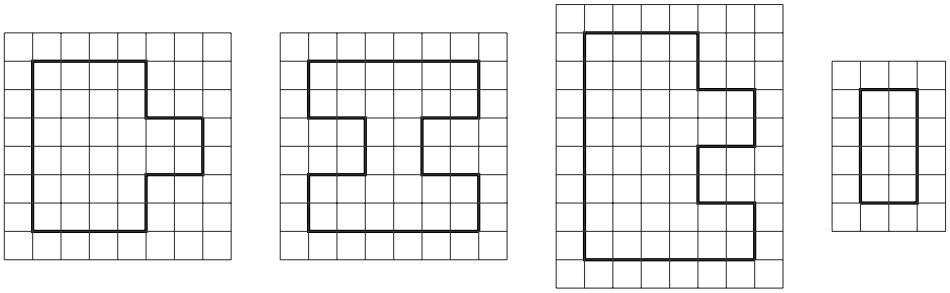

b)

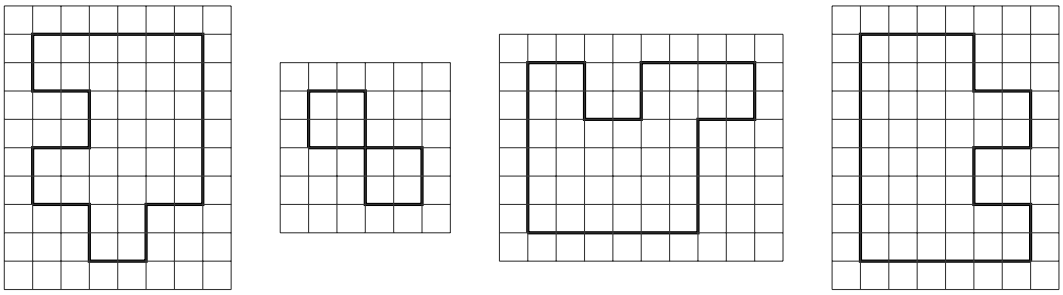

c)

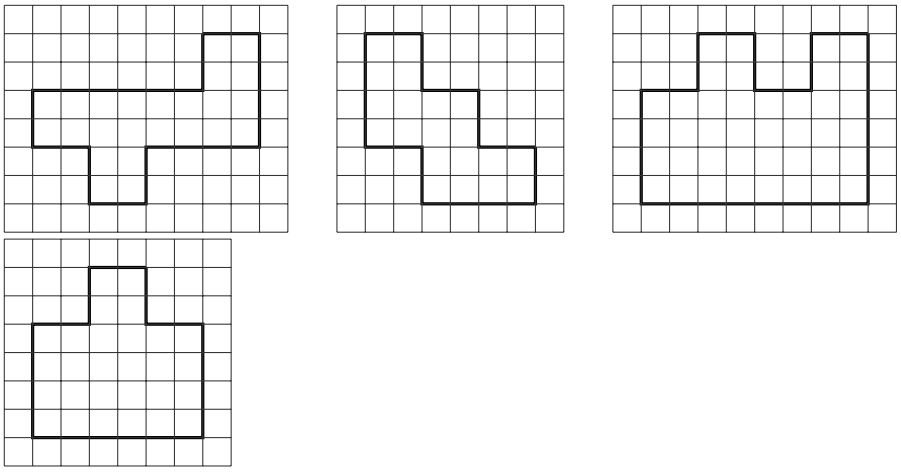

4)

Pick the shape with the largest area.

a)

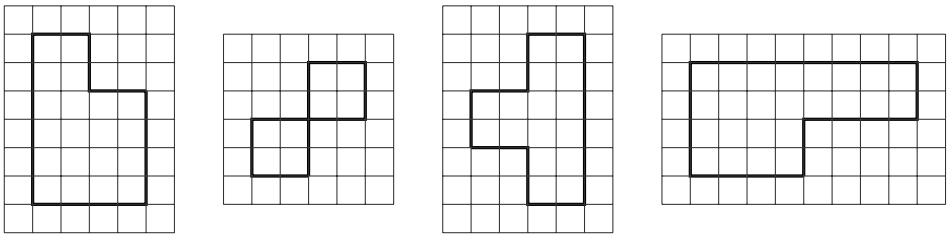

b)

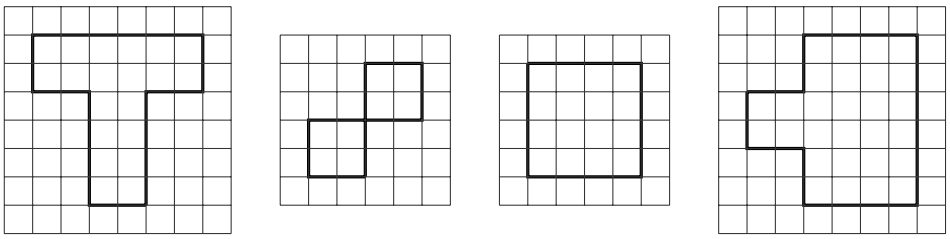

c)

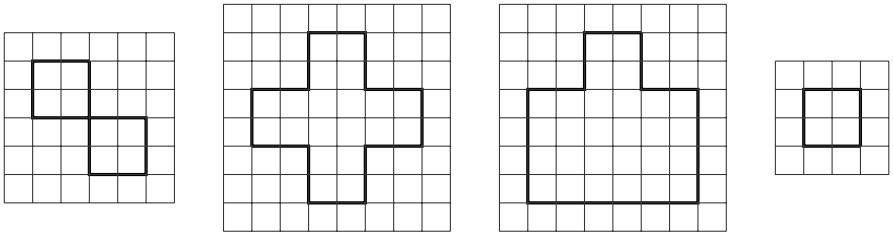

Good Luck!