Worksheet

02/22/2020

Free on dw-math.com

Problem quickname: 7761

1)

Quick: 7761

Only three shapes have point symmetry. Which ones?

a)

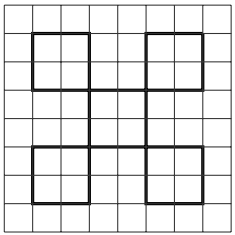

yes!

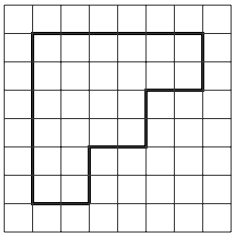

no!

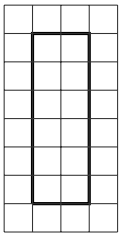

yes!

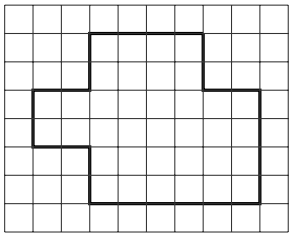

no!

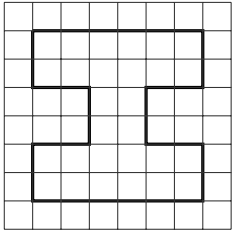

yes!

b)

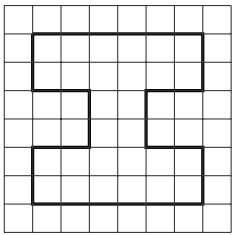

yes!

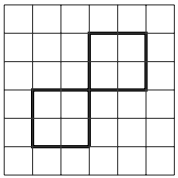

yes!

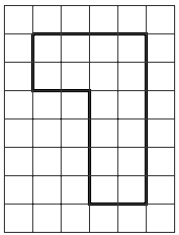

no!

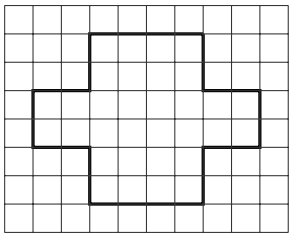

yes!

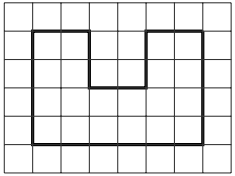

no!

c)

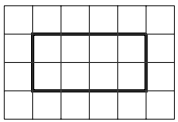

yes!

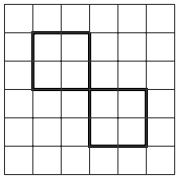

yes!

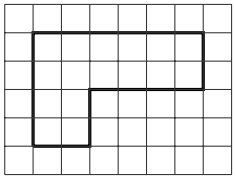

no!

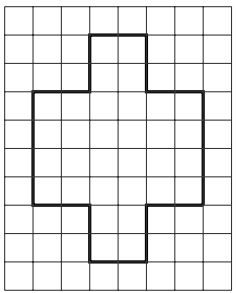

yes!

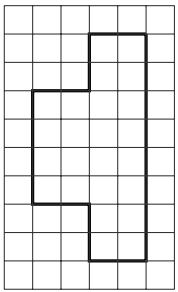

no!

2)

Quick: 7761

Only three shapes have point symmetry. Which ones?

a)

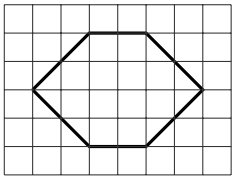

yes!

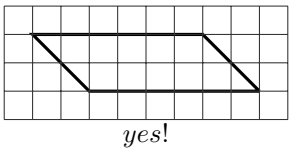

yes!

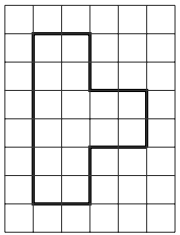

no!

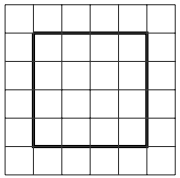

yes!

b)

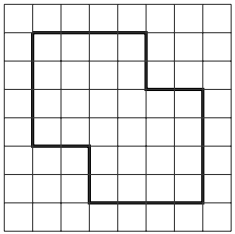

yes!

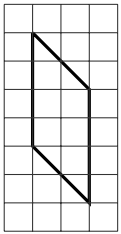

yes!

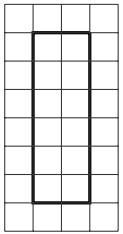

yes!

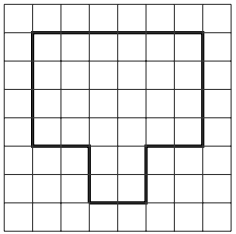

no!

c)

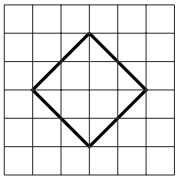

yes!

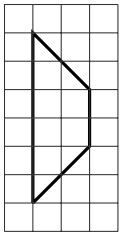

no!

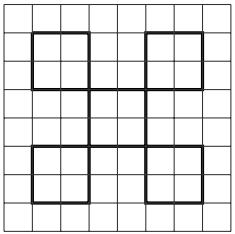

yes!

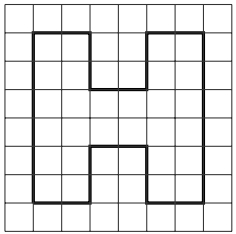

yes!

3)

Quick: 7761

Only three shapes have mirror symmetry. Which ones?

a)

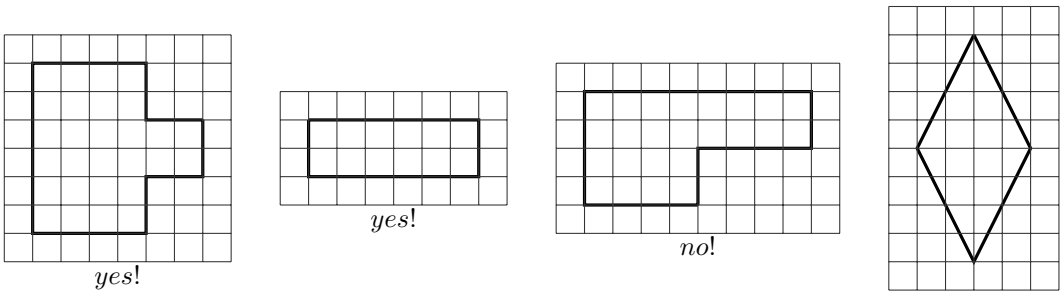

yes! *yes*! *no*! *yes*!

b)

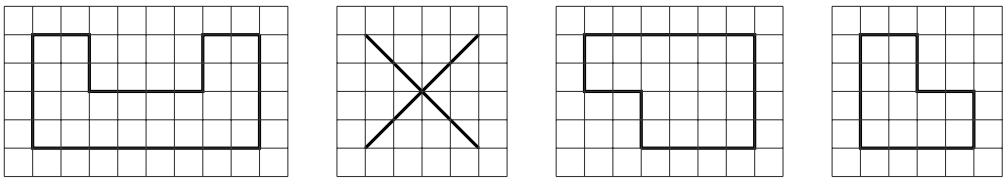

yes! *yes*! *no*! *yes*!

c)

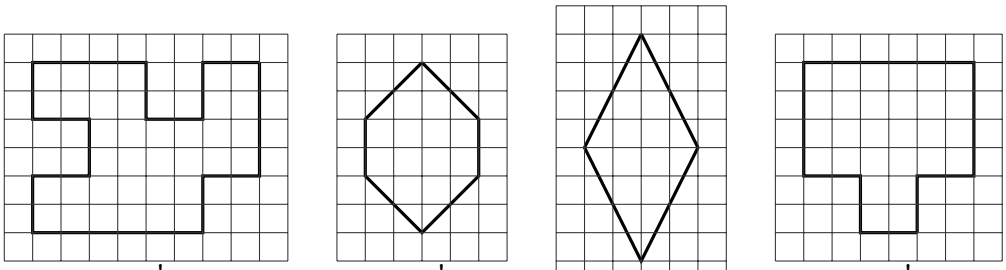

no! *yes*! *yes*! *yes*!

4)

Quick: 7761

Which of these shapes have point symmetry?

a)

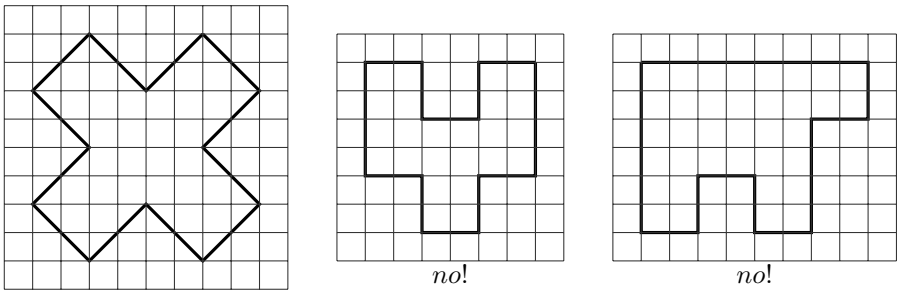

yes! *no*! *no*!

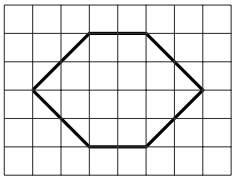

yes!

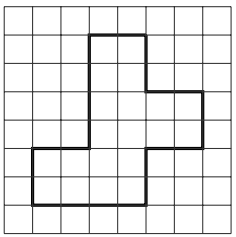

no!

b)

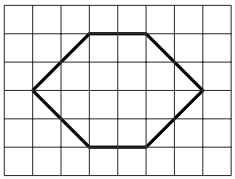

yes!

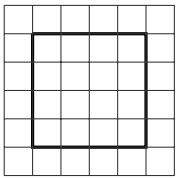

yes!

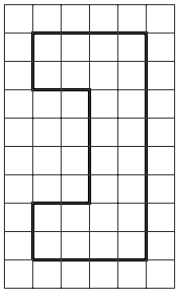

no!

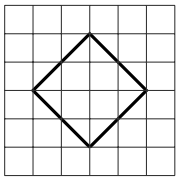

yes!

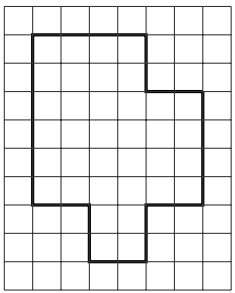

no!

c)

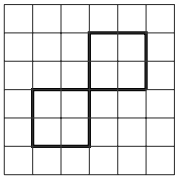

yes!

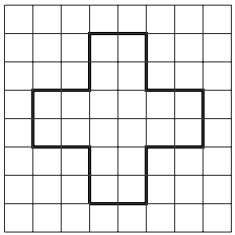

yes!

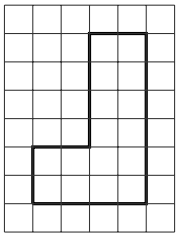

no!

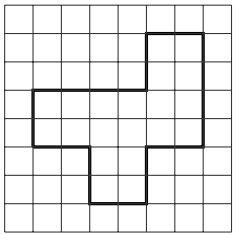

no!

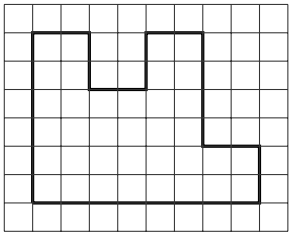

no!

Good Luck!