Worksheet

05/12/2019

Free on dw-math.com

Problem quickname: 7975

1)

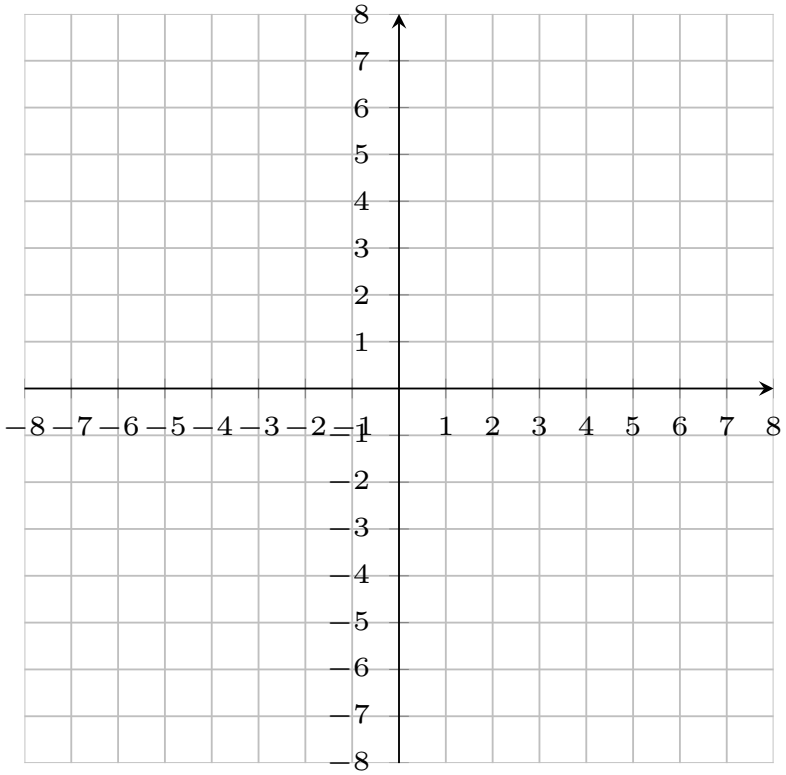

Mark the points on the coordinate plane. Connect the points with straight lines so that they form a closed shape.

A(-4|-8), B(0|-8), C(0|2), D(-6|2), E(-6|-3), F(-4|-3)

2)

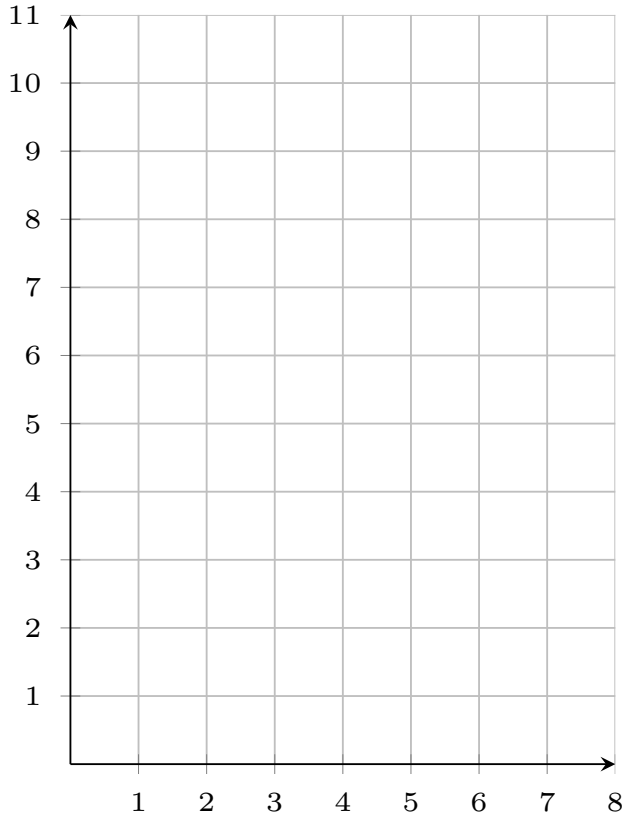

Mark the points on the coordinate plane. Connect the points with straight lines so that

they form a closed shape.

A(1|8), B(1|2), C(5|2), D(5|8)

3)

Draw a suitable coordinate plane and mark the points given. Connect the points with straight lines so that they form a closed shape.

A(-6|-3), B(-2|-3), C(-2|-1), D(0|-1), E(0|3), F(-4|3), G(-4|1), H(-6|1)

4)

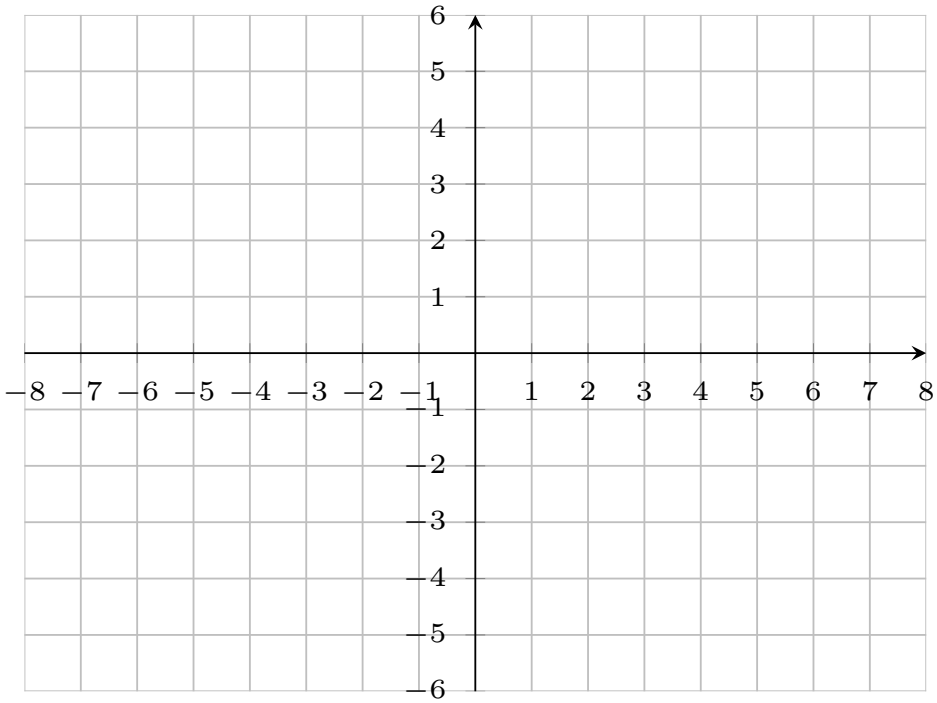

Mark the points on the coordinate plane. Connect the points with straight lines so that

they form a closed shape.

A(7|-6), B(-1|-6), C(-5|-3), D(3|-3)

Good Luck!